Chapter Two

ELECTROSTATIC POTENTIAL AND CAPACITANCE

© NCERT not to be republished

2.1 Introduction

In Chapters 6 and 8 (Class XI), the notion of potential energy was introduced. When an external force does work in taking a body from a point to another against a force like spring force or gravitational force, that work gets stored as potential energy of the body. When the external force is removed, the body moves, gaining kinetic energy and losing an equal amount of potential energy. The sum of kinetic and potential energies is thus conserved. Forces of this kind are called conservative forces. Spring force and gravitational force are examples of conservative forces.

Coulomb force between two (stationary) charges is also a conservative force. This is not surprising, since both have inverse-square dependence on distance and differ mainly in the proportionality constants – the masses in the gravitational law are replaced by charges in Coulomb's law. Thus, like the potential energy of a mass in a gravitational field, we can define electrostatic potential energy of a charge in an electrostatic field.

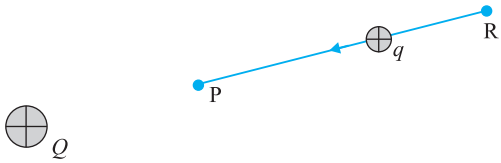

FIGURE 2.1 A test charge q (> 0) is moved from the point R to the point P against the repulsive force on it by the charge Q (> 0) placed at the origin.

Consider an electrostatic field **E** due to some charge configuration. First, for simplicity, consider the field **E** due to a charge Q placed at the origin. Now, imagine that we bring a test charge q from a point R to a point P against the repulsive force on it due to the charge Q. With reference

to Fig. 2.1, this will happen if Q and q are both positive or both negative. For definiteness, let us take Q, $q > 0$.

Two remarks may be made here. First, we assume that the test charge q is so small that it does not disturb the original configuration, namely the charge Q at the origin (or else, we keep Q fixed at the origin by some unspecified force). Second, in bringing the charge q from R to P, we apply an external force $\mathbf{F}_{ext}$ just enough to counter the repulsive electric force $\mathbf{F}_E$ (i.e, $\mathbf{F}_{ext} = -\mathbf{F}_E$). This means there is no net force on or acceleration of the charge q when it is brought from R to P, i.e., it is brought with infinitesimally slow constant speed. In this situation, work done by the external force is the negative of the work done by the electric force, and gets fully stored in the form of potential energy of the charge q. If the external force is removed on reaching P, the electric force will take the charge away from Q – the stored energy (potential energy) at P is used to provide kinetic energy to the charge q in such a way that the sum of the kinetic and potential energies is conserved.

Thus, work done by external forces in moving a charge q from R to P is

$$W_{RP} = \int_R^P \mathbf{F}_{ext} \cdot d\mathbf{r}$$

$$= -\int_R^P \mathbf{F}_E \cdot d\mathbf{r} \qquad (2.1)$$

This work done is against electrostatic repulsive force and gets stored as potential energy.

At every point in electric field, a particle with charge q possesses a certain electrostatic potential energy, this work done increases its potential energy by an amount equal to potential energy difference between points R and P.

Thus, potential energy difference

$$\Delta U = U_P - U_R = W_{RP} \qquad (2.2)$$

(Note here that this displacement is in an opposite sense to the electric force and hence work done by electric field is negative, i.e., $-W_{RP}$.)

Therefore, we can define electric potential energy difference between two points as the work required to be done by an external force in moving (without accelerating) charge q from one point to another for electric field of any arbitrary charge configuration.

Two important comments may be made at this stage:

(i) The right side of Eq. (2.2) depends only on the initial and final positions of the charge. It means that the work done by an electrostatic field in moving a charge from one point to another depends only on the initial and the final points and is independent of the path taken to go from one point to the other. This is the fundamental characteristic of a conservative force. The concept of the potential energy would not be meaningful if the work depended on the path. The path-independence of work done by an electrostatic field can be proved using the Coulomb's law. We omit this proof here.

© NCERT not to be republished

(ii) Equation (2.2) defines *potential energy difference* in terms of the physically meaningful quantity *work*. Clearly, potential energy so defined is undetermined to within an additive constant.What this means is that the actual value of potential energy is not physically significant; it is only the difference of potential energy that is significant. We can always add an arbitrary constant α to potential energy at every point, since this will not change the potential energy difference:

$$(U_P + \alpha) - (U_R + \alpha) = U_P - U_R$$

Put it differently, there is a freedom in choosing the point where potential energy is zero. A convenient choice is to have electrostatic potential energy zero at infinity. With this choice, if we take the point R at infinity, we get from Eq. (2.2)

$$W_{\infty P} = U_P - U_\infty = U_P \tag{2.3}$$

Since the point P is arbitrary, Eq. (2.3) provides us with a definition of potential energy of a charge q at any point. *Potential energy of charge q at a point* (in the presence of field due to any charge configuration) *is the work done by the external force* (equal and opposite to the electric force) *in bringing the charge q from infinity to that point.*

2.2 Electrostatic Potential

Consider any general static charge configuration. We define potential energy of a test charge q in terms of the work done on the charge q. This work is obviously proportional to q, since the force at any point is $q\mathbf{E}$, where $\mathbf{E}$ is the electric field at that point due to the given charge configuration. It is, therefore, convenient to divide the work by the amount of charge q, so that the resulting quantity is independent of q. In other words, work done per unit test charge is characteristic of the electric field associated with the charge configuration. This leads to the idea of electrostatic potential V due to a given charge configuration. From Eq. (2.1), we get:

Work done by external force in bringing a unit positive charge from point R to P

$$= V_P - V_R \quad \left(= \frac{U_P - U_R}{q}\right) \tag{2.4}$$

where V_P and V_R are the electrostatic potentials at P and R, respectively. Note, as before, that it is not the actual value of potential but the potential difference that is physically significant. If, as before, we choose the potential to be zero at infinity, Eq. (2.4) implies:

Work done by an external force in bringing a unit positive charge from infinity to a point = electrostatic potential (V) at that point.

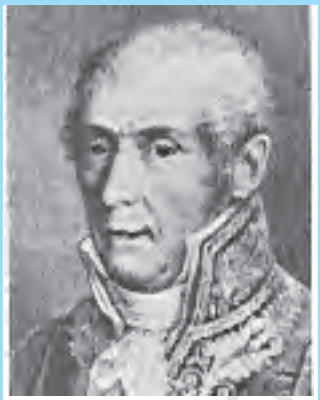

Count Alessandro Volta (1745 – 1827) Italian physicist, professor at Pavia. Volta established that the *animal electricity* observed by Luigi Galvani, 1737–1798, in experiments with frog muscle tissue placed in contact with dissimilar metals, was not due to any exceptional property of animal tissues but was also generated whenever any wet body was sandwiched between dissimilar metals. This led him to develop the first *voltaic pile*, or battery, consisting of a large stack of moist disks of cardboard (electrolyte) sandwiched between disks of metal (electrodes).

COUNT ALESSANDRO VOLTA (1745 –1827)

© NCERT not to be republished

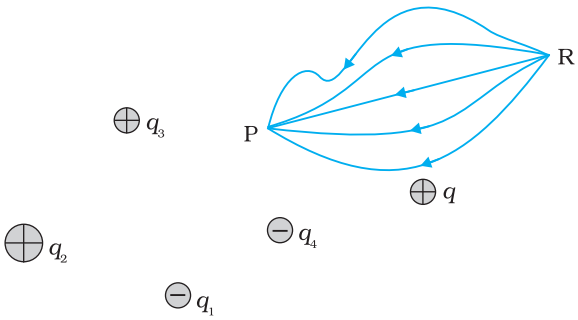

FIGURE 2.2 Work done on a test charge q by the electrostatic field due to any given charge configuration is independent of the path, and depends only on its initial and final positions.

In other words, the electrostatic potential (V) at any point in a region with electrostatic field is the work done in bringing a unit positive charge (without acceleration) from infinity to that point.

The qualifying remarks made earlier regarding potential energy also apply to the definition of potential. To obtain the work done per unit test charge, we should take an infinitesimal test charge δq, obtain the work done δW in bringing it from infinity to the point and determine the ratio $\delta W/\delta q$. Also, the external force at every point of the path is to be equal and opposite to the electrostatic force on the test charge at that point.

2.3 Potential due to a Point Charge

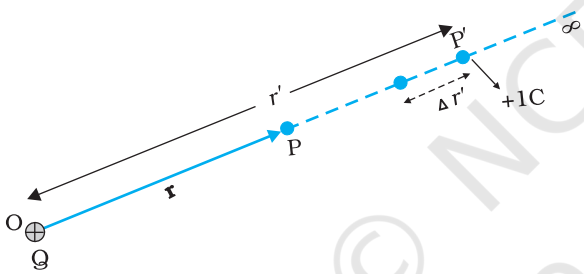

Consider a point charge Q at the origin (Fig. 2.3). For definiteness, take Q to be positive. We wish to determine the potential at any point P with position vector $\mathbf{r}$ from the origin. For that we must calculate the work done in bringing a unit positive test charge from infinity to the point P. For $Q > 0$, the work done against the repulsive force on the test charge is positive. Since work done is independent of the path, we choose a convenient path – along the radial direction from infinity to the point P.

FIGURE 2.3 Work done in bringing a unit positive test charge from infinity to the point P, against the repulsive force of charge Q ($Q > 0$), is the potential at P due to the charge Q.

At some intermediate point P′ on the path, the electrostatic force on a unit positive charge is

$$\frac{Q \times 1}{4\pi\varepsilon_0 r'^2}\hat{\mathbf{r}}' \tag{2.5}$$

where $\hat{\mathbf{r}}'$ is the unit vector along OP′. Work done against this force from $\mathbf{r}'$ to $\mathbf{r}' + \Delta\mathbf{r}'$ is

$$\Delta W = -\frac{Q}{4\pi\varepsilon_0 r'^2}\Delta r' \tag{2.6}$$

The negative sign appears because for $\Delta r' < 0$, ΔW is positive . Total work done (W) by the external force is obtained by integrating Eq. (2.6) from $r' = \infty$ to $r' = r$,

$$W = -\int_{\infty}^{r} \frac{Q}{4\pi\varepsilon_0 r'^2} dr' = \frac{Q}{4\pi\varepsilon_0 r'}\bigg|_{\infty}^{r} = \frac{Q}{4\pi\varepsilon_0 r} \tag{2.7}$$

This, by definition is the potential at P due to the charge Q

$$V(r) = \frac{Q}{4\pi\varepsilon_0 r} \tag{2.8}$$

© NCERT not to be republished

Equation (2.8) is true for any sign of the charge Q, though we considered $Q > 0$ in its derivation. For $Q < 0$, $V < 0$, i.e., work done (by the external force) per unit positive test charge in bringing it from infinity to the point is negative. This is equivalent to saying that work done by the electrostatic force in bringing the unit positive charge form infinity to the point P is positive. [This is as it should be, since for $Q < 0$, the force on a unit positive test charge is attractive, so that the electrostatic force and the displacement (from infinity to P) are in the same direction.] Finally, we note that Eq. (2.8) is consistent with the choice that potential at infinity be zero.

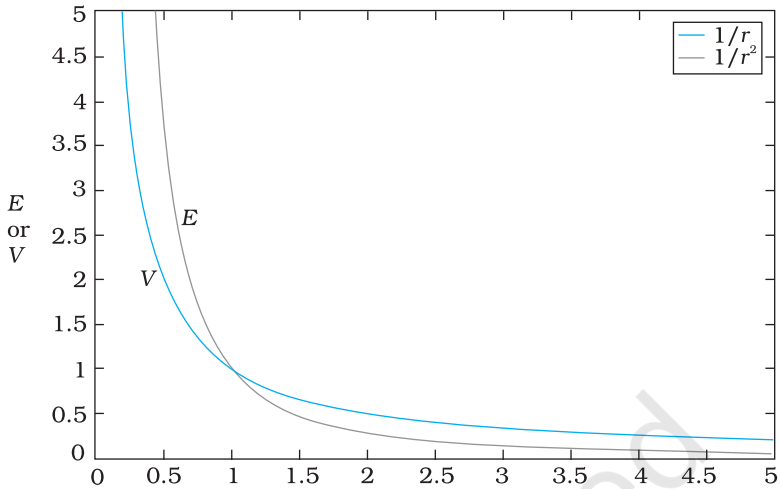

FIGURE 2.4 Variation of potential V with r [in units of $(Q/4\pi\varepsilon_0)$ m^{-1}] (blue curve) and field with r [in units of $(Q/4\pi\varepsilon_0)$ m^{-2}] (black curve) for a point charge Q.

Figure (2.4) shows how the electrostatic potential ($\propto 1/r$) and the electrostatic field ($\propto 1/r^2$) varies with r.

Example 2.1

(a) Calculate the potential at a point P due to a charge of 4×10^{-7}C located 9 cm away.

(b) Hence obtain the work done in bringing a charge of 2×10^{-9} C from infinity to the point P. Does the answer depend on the path along which the charge is brought?

Solution

(a) $$V = \frac{1}{4\pi\varepsilon_0}\frac{Q}{r} = 9\times10^9 \text{ Nm}^2 \text{ C}^{-2} \times \frac{4\times10^{-7}\text{C}}{0.09\text{m}}$$

$$= 4 \times 10^4 \text{ V}$$

(b) $W = qV = 2 \times 10^{-9}\text{C} \times 4 \times 10^4\text{V}$

$= 8 \times 10^{-5}$ J

No, work done will be path independent. Any arbitrary infinitesimal path can be resolved into two perpendicular displacements: One along **r** and another perpendicular to **r**. The work done corresponding to the later will be zero.

EXAMPLE 2.1

2.4 Potential due to an Electric Dipole

As we learnt in the last chapter, an electric dipole consists of two charges q and $-q$ separated by a (small) distance $2a$. Its total charge is zero. It is characterised by a dipole moment vector **p** whose magnitude is $q \times 2a$ and which points in the direction from $-q$ to q (Fig. 2.5). We also saw that the electric field of a dipole at a point with position vector **r** depends not just on the magnitude r, but also on the angle between **r** and **p**. Further,

© NCERT not to be republished

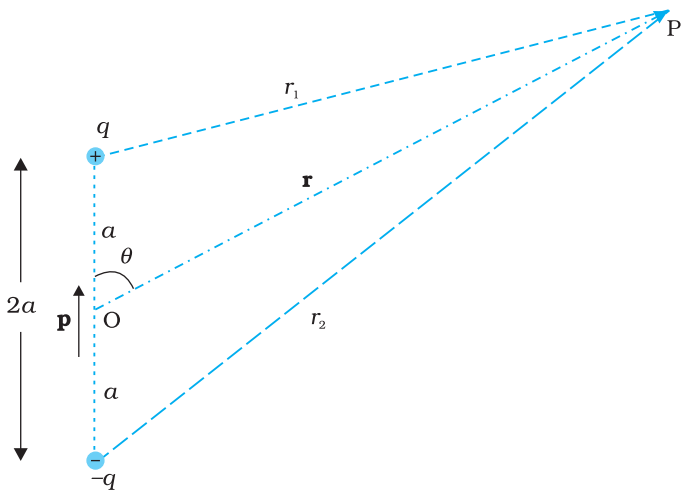

FIGURE 2.5 Quantities involved in the calculation of potential due to a dipole.

the field falls off, at large distance, not as $1/r^2$ (typical of field due to a single charge) but as $1/r^3$. We, now, determine the electric potential due to a dipole and contrast it with the potential due to a single charge.

As before, we take the origin at the centre of the dipole. Now we know that the electric field obeys the superposition principle. Since potential is related to the work done by the field, electrostatic potential also follows the superposition principle. Thus, the potential due to the dipole is the sum of potentials due to the charges q and $-q$

$$V = \frac{1}{4\pi\varepsilon_0}\left(\frac{q}{r_1} - \frac{q}{r_2}\right) \tag{2.9}$$

where r_1 and r_2 are the distances of the point P from q and $-q$, respectively.

Now, by geometry,

$$r_1^2 = r^2 + a^2 - 2ar\cos\theta$$

$$r_2^2 = r^2 + a^2 + 2ar\cos\theta \tag{2.10}$$

We take r much greater than a ($r >> a$) and retain terms only upto the first order in a/r

$$\cong r^2\left(1 - \frac{2a\cos\theta}{r}\right) \tag{2.11}$$

Similarly,

$$r_2^2 \cong r^2\left(1 + \frac{2a\cos\theta}{r}\right) \tag{2.12}$$

Using the Binomial theorem and retaining terms upto the first order in a/r; we obtain,

$$\frac{1}{r_1} \cong \frac{1}{r}\left(1 - \frac{2a\cos\theta}{r}\right)^{-1/2} \cong \frac{1}{r}\left(1 + \frac{a}{r}\cos\theta\right) \tag{2.13(a)}$$

$$\frac{1}{r_2} \cong \frac{1}{r}\left(1 + \frac{2a\cos\theta}{r}\right)^{-1/2} \cong \frac{1}{r}\left(1 - \frac{a}{r}\cos\theta\right) \tag{2.13(b)}$$

Using Eqs. (2.9) and (2.13) and $p = 2qa$, we get

$$V = \frac{q}{4\pi\varepsilon_0}\frac{2a\cos\theta}{r^2} = \frac{p\cos\theta}{4\pi\varepsilon_0 r^2} \tag{2.14}$$

Now, $p\cos\theta = \mathbf{p}\cdot\hat{\mathbf{r}}$

© NCERT not to be republished

where $\hat{\mathbf{r}}$ is the unit vector along the position vector **OP**.

The electric potential of a dipole is then given by

$$V = \frac{1}{4\pi\varepsilon_0}\frac{\mathbf{p}\cdot\hat{\mathbf{r}}}{r^2}; \qquad (r >> a) \tag{2.15}$$

Equation (2.15) is, as indicated, approximately true only for distances large compared to the size of the dipole, so that higher order terms in a/r are negligible. For a point dipole **p** at the origin, Eq. (2.15) is, however, exact.

From Eq. (2.15), potential on the dipole axis ($\theta = 0, \pi$) is given by

$$V = \pm\frac{1}{4\pi\varepsilon_0}\frac{p}{r^2} \tag{2.16}$$

(Positive sign for $\theta = 0$, negative sign for $\theta = \pi$.) The potential in the equatorial plane ($\theta = \pi/2$) is zero.

The important contrasting features of electric potential of a dipole from that due to a single charge are clear from Eqs. (2.8) and (2.15):

(i) The potential due to a dipole depends not just on r but also on the angle between the position vector **r** and the dipole moment vector **p**. (It is, however, axially symmetric about **p**. That is, if you rotate the position vector **r** about **p**, keeping θ fixed, the points corresponding to P on the cone so generated will have the same potential as at P.)

(ii) The electric dipole potential falls off, at large distance, as $1/r^2$, not as $1/r$, characteristic of the potential due to a single charge. (You can refer to the Fig. 2.5 for graphs of $1/r^2$ versus r and $1/r$ versus r, drawn there in another context.)

2.5 Potential due to a System of Charges

Consider a system of charges $q_1, q_2, \ldots, q_n$ with position vectors $\mathbf{r}_1, \mathbf{r}_2, \ldots, \mathbf{r}_n$ relative to some origin (Fig. 2.6). The potential V_1 at P due to the charge q_1 is

$$V_1 = \frac{1}{4\pi\varepsilon_0}\frac{q_1}{r_{1P}}$$

where r_{1P} is the distance between q_1 and P.

Similarly, the potential V_2 at P due to q_2 and V_3 due to q_3 are given by

$$V_2 = \frac{1}{4\pi\varepsilon_0}\frac{q_2}{r_{2P}}, \quad V_3 = \frac{1}{4\pi\varepsilon_0}\frac{q_3}{r_{3P}}$$

where r_{2P} and r_{3P} are the distances of P from charges q_2 and q_3, respectively; and so on for the potential due to other charges. By the superposition principle, the potential V at P due to the total charge configuration is the algebraic sum of the potentials due to the individual charges

$$V = V_1 + V_2 + \ldots + V_n \tag{2.17}$$

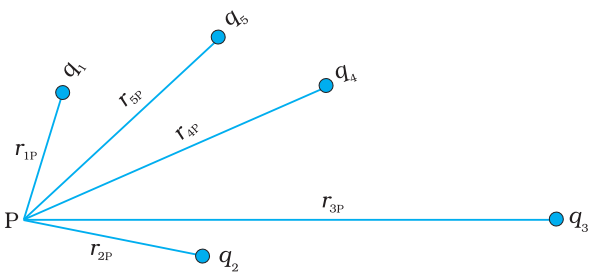

FIGURE 2.6 Potential at a point due to a system of charges is the sum of potentials due to individual charges.

© NCERT not to be republished

$$= \frac{1}{4\pi\varepsilon_0}\left(\frac{q_1}{r_{1P}} + \frac{q_2}{r_{2P}} + \ldots\ldots + \frac{q_n}{r_{nP}}\right) \qquad (2.18)$$

If we have a continuous charge distribution characterised by a charge density $\rho(\mathbf{r})$, we divide it, as before, into small volume elements each of size Δv and carrying a charge $\rho\Delta v$. We then determine the potential due to each volume element and sum (strictly speaking , integrate) over all such contributions, and thus determine the potential due to the entire distribution.

We have seen in Chapter 1 that for a uniformly charged spherical shell, the electric field outside the shell is as if the entire charge is concentrated at the centre. Thus, the potential outside the shell is given by

$$V = \frac{1}{4\pi\varepsilon_0}\frac{q}{r} \quad (r \geq R) \qquad [2.19(a)]$$

where q is the total charge on the shell and R its radius. The electric field inside the shell is zero. This implies (Section 2.6) that potential is constant inside the shell (as no work is done in moving a charge inside the shell), and, therefore, equals its value at the surface, which is

$$V = \frac{1}{4\pi\varepsilon_0}\frac{q}{R} \qquad [2.19(b)]$$

EXAMPLE 2.2

Example 2.2 Two charges 3×10^{-8} C and -2×10^{-8} C are located 15 cm apart. At what point on the line joining the two charges is the electric potential zero? Take the potential at infinity to be zero.

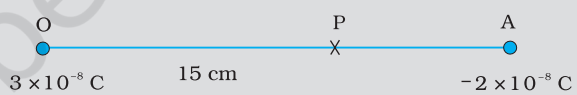

FIGURE 2.7

Solution Let us take the origin O at the location of the positive charge. The line joining the two charges is taken to be the x-axis; the negative charge is taken to be on the right side of the origin (Fig. 2.7).

Let P be the required point on the x-axis where the potential is zero. If x is the x-coordinate of P, obviously x must be positive. (There is no possibility of potentials due to the two charges adding up to zero for $x < 0$.) If x lies between O and A, we have

$$\frac{1}{4\pi\varepsilon_0}\left[\frac{3\times10^{-8}}{x\times10^{-2}} - \frac{2\times10^{-8}}{(15-x)\times10^{-2}}\right] = 0$$

where x is in cm. That is,

$$\frac{3}{x} - \frac{2}{15-x} = 0$$

which gives x = 9 cm.

If x lies on the extended line OA, the required condition is

$$\frac{3}{x} - \frac{2}{x-15} = 0$$

© NCERT not to be republished

which gives

$x = 45$ cm

Thus, electric potential is zero at 9 cm and 45 cm away from the positive charge on the side of the negative charge. Note that the formula for potential used in the calculation required choosing potential to be zero at infinity.

EXAMPLE 2.2

Example 2.3

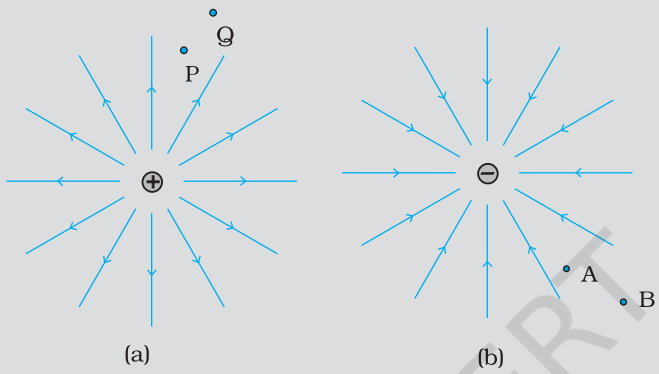

FIGURE 2.8

Figures 2.8 (a) and (b) show the field lines of a positive and negative point charge respectively.

(a) Give the signs of the potential difference $V_P - V_Q$; $V_B - V_A$.

(b) Give the sign of the potential energy difference of a small negative charge between the points Q and P; A and B.

(c) Give the sign of the work done by the field in moving a small positive charge from Q to P.

(d) Give the sign of the work done by the external agency in moving a small negative charge from B to A.

(e) Does the kinetic energy of a small negative charge increase or decrease in going from B to A?

Solution

(a) As $V \propto \frac{1}{r}$, $V_P > V_Q$. Thus, $(V_P - V_Q)$ is positive. Also V_B is less negative than V_A. Thus, $V_B > V_A$ or $(V_B - V_A)$ is positive.

(b) A small negative charge will be attracted towards positive charge. The negative charge moves from higher potential energy to lower potential energy. Therefore the sign of potential energy difference of a small negative charge between Q and P is positive.
Similarly, $(\text{P.E.})_A > (\text{P.E.})_B$ and hence sign of potential energy differences is positive.

(c) In moving a small positive charge from Q to P, work has to be done by an external agency against the electric field. Therefore, work done by the field is negative.

(d) In moving a small negative charge from B to A work has to be done by the external agency. It is positive.

(e) Due to force of repulsion on the negative charge, velocity decreases and hence the kinetic energy decreases in going from B to A.

EXAMPLE 2.3

PHYSICS

Electric potential, equipotential surfaces:
http://video.mit.edu/watch/4-electrostatic-potential-elctric-energy-ev-conservative-field-equipotential-surfaces-12584/

© NCERT not to be republished

2.6 Equipotential Surfaces

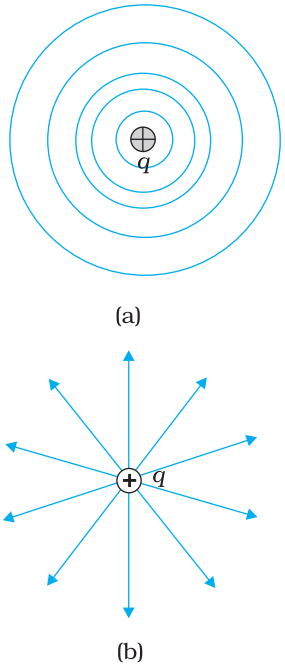

FIGURE 2.9 For a single charge q (a) equipotential surfaces are spherical surfaces centred at the charge, and (b) electric field lines are radial, starting from the charge if $q > 0$.

An equipotential surface is a surface with a constant value of potential at all points on the surface. For a single charge q, the potential is given by Eq. (2.8):

$$V = \frac{1}{4\pi\varepsilon_o}\frac{q}{r}$$

This shows that V is a constant if r is constant . Thus, equipotential surfaces of a single point charge are concentric spherical surfaces centred at the charge.

Now the electric field lines for a single charge q are radial lines starting from or ending at the charge, depending on whether q is positive or negative. Clearly, the electric field at every point is normal to the equipotential surface passing through that point. This is true in general: *for any charge configuration, equipotential surface through a point is normal to the electric field at that point*. The proof of this statement is simple.

If the field were not normal to the equipotential surface, it would have non-zero component along the surface. To move a unit test charge against the direction of the component of the field, work would have to be done. But this is in contradiction to the definition of an equipotential surface: there is no potential difference between any two points on the surface and no work is required to move a test charge on the surface. The electric field must, therefore, be normal to the equipotential surface at every point. Equipotential surfaces offer an alternative visual picture in addition to the picture of electric field lines around a charge configuration.

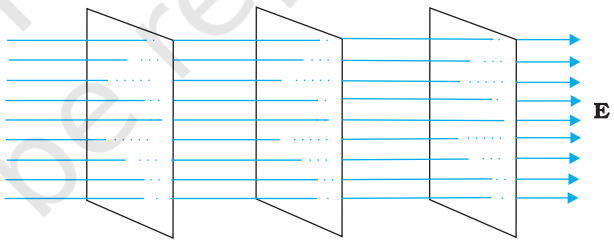

FIGURE 2.10 Equipotential surfaces for a uniform electric field.

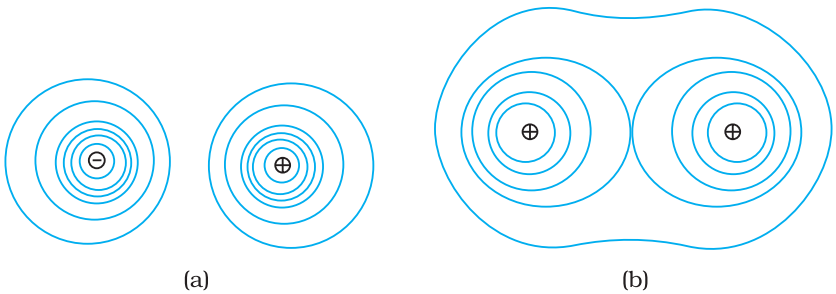

FIGURE 2.11 Some equipotential surfaces for (a) a dipole, (b) two identical positive charges.

For a uniform electric field **E**, say, along the x -axis, the equipotential surfaces are planes normal to the x -axis, i.e., planes parallel to the y-z plane (Fig. 2.10). Equipotential surfaces for (a) a dipole and (b) two identical positive charges are shown in Fig. 2.11.

© NCERT not to be republished

2.6.1 Relation between field and potential

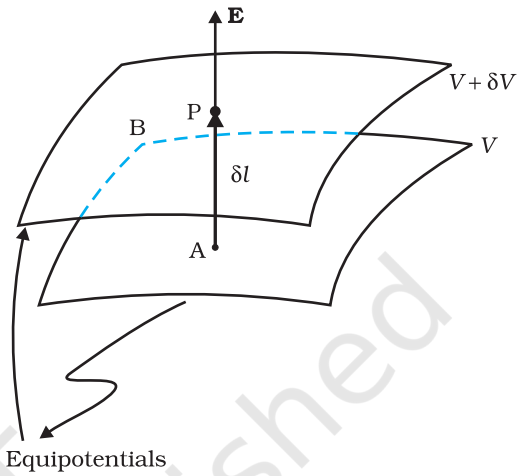

FIGURE 2.12 From the potential to the field.

Consider two closely spaced equipotential surfaces A and B (Fig. 2.12) with potential values V and $V + \delta V$, where δV is the change in V in the direction of the electric field **E**. Let P be a point on the surface B. δl is the perpendicular distance of the surface A from P. Imagine that a unit positive charge is moved along this perpendicular from the surface B to surface A against the electric field. The work done in this process is $|\mathbf{E}|\delta l$.

This work equals the potential difference $V_A - V_B$.

Thus,

$$|\mathbf{E}|\delta l = V - (V + \delta V) = -\delta V$$

$$\text{i.e., } |\mathbf{E}| = -\frac{\delta V}{\delta l} \qquad (2.20)$$

Since δV is negative, $\delta V = -|\delta V|$. we can rewrite Eq (2.20) as

$$|\mathbf{E}| = -\frac{\delta V}{\delta l} = +\frac{|\delta V|}{\delta l} \qquad (2.21)$$

We thus arrive at two important conclusions concerning the relation between electric field and potential:

(i) *Electric field is in the direction in which the potential decreases steepest.*

(ii) *Its magnitude is given by the change in the magnitude of potential per unit displacement normal to the equipotential surface at the point.*

2.7 Potential Energy of a System of Charges

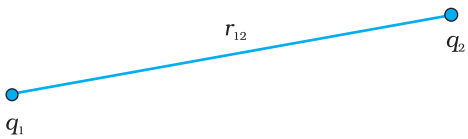

Consider first the simple case of two charges q_1 and q_2 with position vector $\mathbf{r}_1$ and $\mathbf{r}_2$ relative to some origin. Let us calculate the work done (externally) in building up this configuration. This means that we consider the charges q_1 and q_2 initially at infinity and determine the work done by an external agency to bring the charges to the given locations. Suppose, first the charge q_1 is brought from infinity to the point $\mathbf{r}_1$. There is no external field against which work needs to be done, so work done in bringing q_1 from infinity to $\mathbf{r}_1$ is zero. This charge produces a potential in space given by

$$V_1 = \frac{1}{4\pi\varepsilon_0}\frac{q_1}{r_{1P}}$$

where r_{1P} is the distance of a point P in space from the location of q_1. From the definition of potential, work done in bringing charge q_2 from infinity to the point $\mathbf{r}_2$ is q_2 times the potential at $\mathbf{r}_2$ due to q_1:

$$\text{work done on } q_2 = \frac{1}{4\pi\varepsilon_0}\frac{q_1 q_2}{r_{12}}$$

© NCERT not to be republished

FIGURE 2.13 Potential energy of a system of charges q_1 and q_2 is directly proportional to the product of charges and inversely to the distance between them.

where r_{12} is the distance between points 1 and 2.

Since electrostatic force is conservative, this work gets stored in the form of potential energy of the system. Thus, the potential energy of a system of two charges q_1 and q_2 is

$$U = \frac{1}{4\pi\varepsilon_0}\frac{q_1 q_2}{r_{12}} \tag{2.22}$$

Obviously, if q_2 was brought first to its present location and q_1 brought later, the potential energy U would be the same. More generally, the potential energy expression, Eq. (2.22), is unaltered whatever way the charges are brought to the specified locations, because of path-independence of work for electrostatic force.

Equation (2.22) is true for any sign of q_1 and q_2. If $q_1 q_2 > 0$, potential energy is positive. This is as expected, since for like charges ($q_1 q_2 > 0$), electrostatic force is repulsive and a positive amount of work is needed to be done against this force to bring the charges from infinity to a finite distance apart. For unlike charges ($q_1 q_2 < 0$), the electrostatic force is attractive. In that case, a positive amount of work is needed against this force to take the charges from the given location to infinity. In other words, a negative amount of work is needed for the reverse path (from infinity to the present locations), so the potential energy is negative.

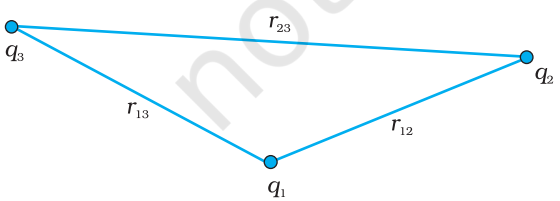

FIGURE 2.14 Potential energy of a system of three charges is given by Eq. (2.26), with the notation given in the figure.

Equation (2.22) is easily generalised for a system of any number of point charges. Let us calculate the potential energy of a system of three charges q_1, q_2 and q_3 located at $\mathbf{r}_1$, $\mathbf{r}_2$, $\mathbf{r}_3$, respectively. To bring q_1 first from infinity to $\mathbf{r}_1$, no work is required. Next we bring q_2 from infinity to $\mathbf{r}_2$. As before, work done in this step is

$$q_2 V_1(\mathbf{r}_2) = \frac{1}{4\pi\varepsilon_0}\frac{q_1 q_2}{r_{12}} \tag{2.23}$$

The charges q_1 and q_2 produce a potential, which at any point P is given by

$$V_{1,2} = \frac{1}{4\pi\varepsilon_0}\left(\frac{q_1}{r_{1P}} + \frac{q_2}{r_{2P}}\right) \tag{2.24}$$

Work done next in bringing q_3 from infinity to the point $\mathbf{r}_3$ is q_3 times $V_{1,2}$ at $\mathbf{r}_3$

$$q_3 V_{1,2}(\mathbf{r}_3) = \frac{1}{4\pi\varepsilon_0}\left(\frac{q_1 q_3}{r_{13}} + \frac{q_2 q_3}{r_{23}}\right) \tag{2.25}$$

The total work done in assembling the charges at the given locations is obtained by adding the work done in different steps [Eq. (2.23) and Eq. (2.25)],

$$U = \frac{1}{4\pi\varepsilon_0}\left(\frac{q_1 q_2}{r_{12}} + \frac{q_1 q_3}{r_{13}} + \frac{q_2 q_3}{r_{23}}\right) \tag{2.26}$$

Again, because of the conservative nature of the electrostatic force (or equivalently, the path independence of work done), the final expression for U, Eq. (2.26), is independent of the manner in which the configuration is assembled. *The potential energy*

© NCERT not to be republished

is characteristic of the present state of configuration, and not the way the state is achieved.

Example 2.4

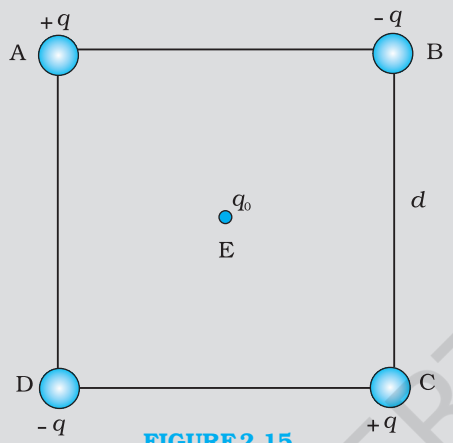

FIGURE 2.15

Solution

Four charges are arranged at the corners of a square ABCD of side d, as shown in Fig. 2.15.(a) Find the work required to put together this arrangement. (b) A charge q_0 is brought to the centre E of the square, the four charges being held fixed at its corners. How much extra work is needed to do this?

(a) Since the work done depends on the final arrangement of the charges, and not on how they are put together, we calculate work needed for one way of putting the charges at A, B, C and D. Suppose, first the charge $+q$ is brought to A, and then the charges $-q$, $+q$, and $-q$ are brought to B, C and D, respectively. The total work needed can be calculated in steps:

(i) Work needed to bring charge $+q$ to A when no charge is present elsewhere: this is zero.

(ii) Work needed to bring $-q$ to B when $+q$ is at A. This is given by (charge at B) × (electrostatic potential at B due to charge $+q$ at A)

$$= -q \times \left(\frac{q}{4\pi\varepsilon_0 d}\right) = -\frac{q^2}{4\pi\varepsilon_0 d}$$

(iii) Work needed to bring charge $+q$ to C when $+q$ is at A and $-q$ is at B. This is given by (charge at C) × (potential at C due to charges at A and B)

$$= +q\left(\frac{+q}{4\pi\varepsilon_0 d\sqrt{2}} + \frac{-q}{4\pi\varepsilon_0 d}\right)$$

$$= \frac{-q^2}{4\pi\varepsilon_0 d}\left(1 - \frac{1}{\sqrt{2}}\right)$$

(iv) Work needed to bring $-q$ to D when $+q$ at A, $-q$ at B, and $+q$ at C. This is given by (charge at D) × (potential at D due to charges at A, B and C)

$$= -q\left(\frac{+q}{4\pi\varepsilon_0 d} + \frac{-q}{4\pi\varepsilon_0 d\sqrt{2}} + \frac{q}{4\pi\varepsilon_0 d}\right)$$

$$= \frac{-q^2}{4\pi\varepsilon_0 d}\left(2 - \frac{1}{\sqrt{2}}\right)$$

EXAMPLE 2.4

© NCERT not to be republished

EXAMPLE 2.4

Add the work done in steps (i), (ii), (iii) and (iv). The total work required is

$$= \frac{-q^2}{4\pi\varepsilon_0 d}\left\{(0)+(1)+\left(1-\frac{1}{\sqrt{2}}\right)+\left(2-\frac{1}{\sqrt{2}}\right)\right\}$$

$$= \frac{-q^2}{4\pi\varepsilon_0 d}\left(4-\sqrt{2}\right)$$

The work done depends only on the arrangement of the charges, and not how they are assembled. By definition, this is the total electrostatic energy of the charges.

(Students may try calculating same work/energy by taking charges in any other order they desire and convince themselves that the energy will remain the same.)

(b) The extra work necessary to bring a charge q_0 to the point E when the four charges are at A, B, C and D is q_0 × (electrostatic potential at E due to the charges at A, B, C and D). The electrostatic potential at E is clearly zero since potential due to A and C is cancelled by that due to B and D. Hence no work is required to bring any charge to point E.

2.8 POTENTIAL ENERGY IN AN EXTERNAL FIELD

2.8.1 Potential energy of a single charge

In Section 2.7, the source of the electric field was specified – the charges and their locations - and the potential energy of the system of those charges was determined. In this section, we ask a related but a distinct question. What is the potential energy of a charge q in a given field? This question was, in fact, the starting point that led us to the notion of the electrostatic potential (Sections 2.1 and 2.2). But here we address this question again to clarify in what way it is different from the discussion in Section 2.7.

The main difference is that we are now concerned with the potential energy of a charge (or charges) in an *external* field. The external field **E** is *not* produced by the given charge(s) whose potential energy we wish to calculate. **E** is produced by sources external to the given charge(s).The external sources may be known, but often they are unknown or unspecified; what is specified is the electric field **E** or the electrostatic potential V due to the external sources. We assume that the charge q does not significantly affect the sources producing the external field. This is true if q is very small, or the external sources are held fixed by other unspecified forces. Even if q is finite, its influence on the external sources may still be ignored in the situation when very strong sources far away at infinity produce a finite field **E** in the region of interest. Note again that we are interested in determining the potential energy of a given charge q (and later, a system of charges) in the external field; we are not interested in the potential energy of the sources producing the external electric field.

The external electric field **E** and the corresponding external potential V may vary from point to point. By definition, V at a point P is the work done in bringing a unit positive charge from infinity to the point P.

© NCERT not to be republished

(We continue to take potential at infinity to be zero.) Thus, work done in bringing a charge q from infinity to the point P in the external field is qV. This work is stored in the form of potential energy of q. If the point P has position vector **r** relative to some origin, we can write:

Potential energy of q at **r** in an external field

$$= qV(\mathbf{r}) \tag{2.27}$$

where $V(\mathbf{r})$ is the external potential at the point **r**.

Thus, if an electron with charge $q = e = 1.6\times10^{-19}$ C is accelerated by a potential difference of ΔV = 1 volt, it would gain energy of $q\Delta V = 1.6 \times 10^{-19}$J. This unit of energy is defined as 1 *electron volt* or 1eV, i.e., 1 eV=1.6×10^{-19}J. The units based on eV are most commonly used in atomic, nuclear and particle physics, (1 keV = 10^3eV = 1.6×10^{-16}J, 1 MeV = 10^6eV = 1.6×10^{-13}J, 1 GeV = 10^9eV = 1.6×10^{-10}J and 1 TeV = 10^{12}eV = 1.6×10^{-7}J). [This has already been defined on Page 117, XI Physics Part I, Table 6.1.]

2.8.2 Potential energy of a system of two charges in an external field

Next, we ask: what is the potential energy of a system of two charges q_1 and q_2 located at $\mathbf{r}_1$ and $\mathbf{r}_2$, respectively, in an external field? First, we calculate the work done in bringing the charge q_1 from infinity to $\mathbf{r}_1$. Work done in this step is $q_1\, V(\mathbf{r}_1)$, using Eq. (2.27). Next, we consider the work done in bringing q_2 to $\mathbf{r}_2$. In this step, work is done not only against the external field **E** but also against the field due to q_1.

Work done on q_2 against the external field

$= q_2\, V(\mathbf{r}_2)$

Work done on q_2 against the field due to q_1

$$= \frac{q_1 q_2}{4\pi\varepsilon_o r_{12}}$$

where r_{12} is the distance between q_1 and q_2. We have made use of Eqs. (2.27) and (2.22). By the superposition principle for fields, we add up the work done on q_2 against the two fields (**E** and that due to q_1):

Work done in bringing q_2 to $\mathbf{r}_2$

$$= q_2 V(\mathbf{r}_2) + \frac{q_1 q_2}{4\pi\varepsilon_o r_{12}} \tag{2.28}$$

Thus,

Potential energy of the system

= the total work done in assembling the configuration

$$= q_1 V(\mathbf{r}_1) + q_2 V(\mathbf{r}_2) + \frac{q_1 q_2}{4\pi\varepsilon_0 r_{12}} \tag{2.29}$$

Example 2.5

(a) Determine the electrostatic potential energy of a system consisting of two charges 7 μC and –2 μC (and with no external field) placed at (–9 cm, 0, 0) and (9 cm, 0, 0) respectively.

(b) How much work is required to separate the two charges infinitely away from each other?

EXAMPLE 2.5

© NCERT not to be republished

EXAMPLE 2.5

(c) Suppose that the same system of charges is now placed in an external electric field $E = A\,(1/r^2)$; $A = 9 \times 10^5$ C m^{-2}. What would the electrostatic energy of the configuration be?

Solution

(a) $U = \dfrac{1}{4\pi\varepsilon_0}\dfrac{q_1 q_2}{r} = 9\times10^9 \times \dfrac{7\times(-2)\times10^{-12}}{0.18} = -0.7\ \text{J}.$

(b) $W = U_2 - U_1 = 0 - U = 0 - (-0.7) = 0.7$ J.

(c) The mutual interaction energy of the two charges remains unchanged. In addition, there is the energy of interaction of the two charges with the external electric field. We find,

$$q_1 V(\mathbf{r}_1) + q_2 V(\mathbf{r}_2) = A\frac{7\mu\text{C}}{0.09\text{m}} + A\frac{-2\mu\text{C}}{0.09\text{m}}$$

and the net electrostatic energy is

$$q_1 V(\mathbf{r}_1) + q_2 V(\mathbf{r}_2) + \frac{q_1 q_2}{4\pi\varepsilon_0 r_{12}} = A\frac{7\,\mu\text{C}}{0.09\,\text{m}} + A\frac{-2\,\mu\text{C}}{0.09\,\text{m}} - 0.7\text{J}$$

$$= 70 - 20 - 0.7 = 49.3\,\text{J}$$

2.8.3 Potential energy of a dipole in an external field

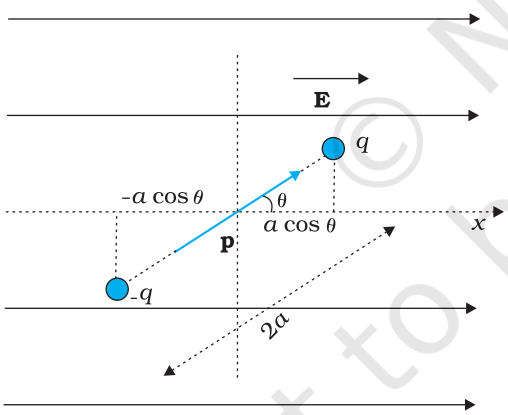

FIGURE 2.16 Potential energy of a dipole in a uniform external field.

Consider a dipole with charges $q_1 = +q$ and $q_2 = -q$ placed in a uniform electric field **E**, as shown in Fig. 2.16.

As seen in the last chapter, in a uniform electric field, the dipole experiences no net force; but experiences a torque **τ** given by

$$\boldsymbol{\tau} = \mathbf{p}\times\mathbf{E} \tag{2.30}$$

which will tend to rotate it (unless **p** is parallel or antiparallel to **E**). Suppose an external torque $\boldsymbol{\tau}_{ext}$ is applied in such a manner that it just neutralises this torque and rotates it in the plane of paper from angle θ_0 to angle θ_1 at an infinitesimal angular speed and *without angular acceleration.* The amount of work done by the external torque will be given by

$$W = \int_{\theta_0}^{\theta_1} \tau_{ext}(\theta)\,d\theta = \int_{\theta_0}^{\theta_1} pE\sin\theta\,d\theta$$

$$= pE\left(\cos\theta_0 - \cos\theta_1\right) \tag{2.31}$$

This work is stored as the potential energy of the system. We can then associate potential energy $U(\theta)$ with an inclination θ of the dipole. Similar to other potential energies, there is a freedom in choosing the angle where the potential energy U is taken to be zero. A natural choice is to take $\theta_0 = \pi/2$. (An explanation for it is provided towards the end of discussion.) We can then write,

$$U(\theta) = pE\left(\cos\frac{\pi}{2} - \cos\theta\right) = -pE\cos\theta = -\mathbf{p}\cdot\mathbf{E} \tag{2.32}$$

© NCERT not to be republished

This expression can alternately be understood also from Eq. (2.29). We apply Eq. (2.29) to the present system of two charges $+q$ and $-q$. The potential energy expression then reads

$$U'(\theta) = q[V(\mathbf{r}_1) - V(\mathbf{r}_2)] - \frac{q^2}{4\pi\varepsilon_0 \times 2a} \tag{2.33}$$

Here, $\mathbf{r}_1$ and $\mathbf{r}_2$ denote the position vectors of $+q$ and $-q$. Now, the potential difference between positions $\mathbf{r}_1$ and $\mathbf{r}_2$ equals the work done in bringing a unit positive charge against field from $\mathbf{r}_2$ to $\mathbf{r}_1$. The displacement parallel to the force is $2a\cos\theta$. Thus, $[V(\mathbf{r}_1) - V(\mathbf{r}_2)] = -E \times 2a\cos\theta$. We thus obtain,

$$U'(\theta) = -pE\cos\theta - \frac{q^2}{4\pi\varepsilon_0 \times 2a} = -\mathbf{p}\cdot\mathbf{E} - \frac{q^2}{4\pi\varepsilon_0 \times 2a} \tag{2.34}$$

We note that $U'(\theta)$ differs from $U(\theta)$ by a quantity which is just a constant for a given dipole. Since a constant is insignificant for potential energy, we can drop the second term in Eq. (2.34) and it then reduces to Eq. (2.32).

We can now understand why we took $\theta_0 = \pi/2$. In this case, the work done against the *external* field $\mathbf{E}$ in bringing $+q$ and $-q$ are equal and opposite and cancel out, i.e., $q[V(\mathbf{r}_1) - V(\mathbf{r}_2)] = 0$.

Example 2.6 A molecule of a substance has a permanent electric dipole moment of magnitude 10^{-29} C m. A mole of this substance is polarised (at low temperature) by applying a strong electrostatic field of magnitude 10^6 V m^{-1}. The direction of the field is suddenly changed by an angle of 60°. Estimate the heat released by the substance in aligning its dipoles along the new direction of the field. For simplicity, assume 100% polarisation of the sample.

Solution Here, dipole moment of each molecules = 10^{-29} C m

As 1 mole of the substance contains 6×10^{23} molecules,

total dipole moment of all the molecules, $p = 6 \times 10^{23} \times 10^{-29}$ C m $= 6 \times 10^{-6}$ C m

Initial potential energy, $U_i = -pE\cos\theta = -6\times10^{-6}\times10^{6}\cos 0° = -6$ J

Final potential energy (when $\theta = 60°$), $U_f = -6 \times 10^{-6} \times 10^{6} \cos 60° = -3$ J

Change in potential energy = -3 J $-$ (-6J) = 3 J

So, there is loss in potential energy. This must be the energy released by the substance in the form of heat in aligning its dipoles.

EXAMPLE 2.6

2.9 Electrostatics of Conductors

Conductors and insulators were described briefly in Chapter 1. Conductors contain mobile charge carriers. In metallic conductors, these charge carriers are electrons. In a metal, the outer (valence) electrons part away from their atoms and are free to move. These electrons are free within the metal but not free to leave the metal. The free electrons form a kind of 'gas'; they collide with each other and with the ions, and move randomly in different directions. In an external electric field, they drift against the direction of the field. The positive ions made up of the nuclei and the bound electrons remain held in their fixed positions. In electrolytic conductors, the charge carriers are both positive and negative ions; but

© NCERT not to be republished

the situation in this case is more involved – the movement of the charge carriers is affected both by the external electric field as also by the so-called chemical forces (see Chapter 3). We shall restrict our discussion to metallic solid conductors. Let us note important results regarding electrostatics of conductors.

1. Inside a conductor, electrostatic field is zero

Consider a conductor, neutral or charged. There may also be an external electrostatic field. In the static situation, when there is no current inside or on the surface of the conductor, the electric field is zero everywhere inside the conductor. This fact can be taken as the defining property of a conductor. A conductor has free electrons. As long as electric field is not zero, the free charge carriers would experience force and drift. In the static situation, the free charges have so distributed themselves that the electric field is zero everywhere inside. *Electrostatic field is zero inside a conductor*.

2. At the surface of a charged conductor, electrostatic field must be normal to the surface at every point

If **E** were not normal to the surface, it would have some non-zero component along the surface. Free charges on the surface of the conductor would then experience force and move. In the static situation, therefore, **E** should have no tangential component. Thus *electrostatic field at the surface of a charged conductor must be normal to the surface at every point*. (For a conductor without any surface charge density, field is zero even at the surface.) See result 5.

3. The interior of a conductor can have no excess charge in the static situation

A neutral conductor has equal amounts of positive and negative charges in every small volume or surface element. When the conductor is charged, the excess charge can reside only on the surface in the static situation. This follows from the Gauss's law. Consider any arbitrary volume element v inside a conductor. On the closed surface S bounding the volume element v, electrostatic field is zero. Thus the total electric flux through S is zero. Hence, by Gauss's law, there is no net charge enclosed by S. But the surface S can be made as small as you like, i.e., the volume v can be made vanishingly small. This means *there is no net charge at any point inside the conductor*, and *any excess charge must reside at the surface*.

4. Electrostatic potential is constant throughout the volume of the conductor and has the same value (as inside) on its surface

This follows from results 1 and 2 above. Since **E** = 0 inside the conductor and has no tangential component on the surface, no work is done in moving a small test charge within the conductor and on its surface. That is, there is no potential difference between any two points inside or on the surface of the conductor. Hence, the result. If the conductor is charged,

© NCERT not to be republished

electric field normal to the surface exists; this means potential will be different for the surface and a point just outside the surface.

In a system of conductors of arbitrary size, shape and charge configuration, each conductor is characterised by a constant value of potential, but this constant may differ from one conductor to the other.

5. Electric field at the surface of a charged conductor

$$\mathbf{E} = \frac{\sigma}{\varepsilon_0}\hat{\mathbf{n}} \qquad (2.35)$$

where σ is the surface charge density and $\hat{\mathbf{n}}$ is a unit vector normal to the surface in the outward direction.

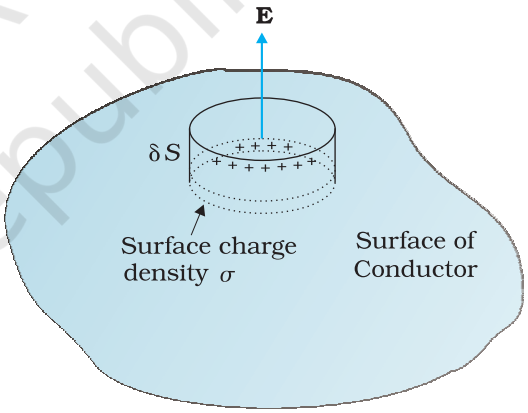

FIGURE 2.17 The Gaussian surface (a pill box) chosen to derive Eq. (2.35) for electric field at the surface of a charged conductor.

To derive the result, choose a pill box (a short cylinder) as the Gaussian surface about any point P on the surface, as shown in Fig. 2.17. The pill box is partly inside and partly outside the surface of the conductor. It has a small area of cross section δS and negligible height.

Just inside the surface, the electrostatic field is zero; just outside, the field is normal to the surface with magnitude E. Thus, the contribution to the total flux through the pill box comes only from the outside (circular) cross-section of the pill box. This equals $\pm E\delta S$ (positive for $\sigma > 0$, negative for $\sigma < 0$), since over the small area δS, **E** may be considered constant and **E** and δS are parallel or antiparallel. The charge enclosed by the pill box is $\sigma\delta S$.

By Gauss's law

$$E\delta S = \frac{|\sigma|\delta S}{\varepsilon_0}$$

$$E = \frac{|\sigma|}{\varepsilon_0} \qquad (2.36)$$

Including the fact that electric field is normal to the surface, we get the vector relation, Eq. (2.35), which is true for both signs of σ. For $\sigma > 0$, electric field is normal to the surface outward; for $\sigma < 0$, electric field is normal to the surface inward.

6. Electrostatic shielding

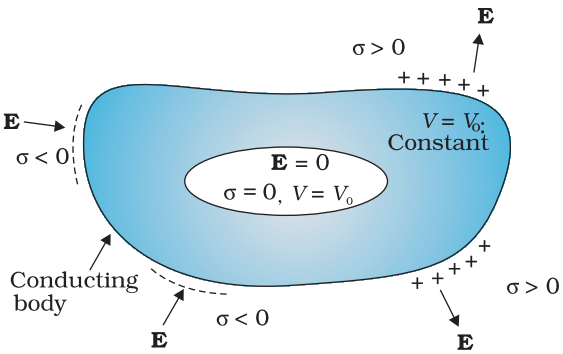

Consider a conductor with a cavity, with no charges inside the cavity. A remarkable result is that the electric field inside the cavity is zero, whatever be the size and shape of the cavity and whatever be the charge on the conductor and the external fields in which it might be placed. We have proved a simple case of this result already: the electric field inside a charged spherical shell is zero. The proof of the result for the shell makes use of the spherical symmetry of the shell (see Chapter 1). But the vanishing of electric field in the (charge-free) cavity of a conductor is, as mentioned above, a very general result. A related result is that even if the conductor

© NCERT not to be republished

FIGURE 2.18 The electric field inside a cavity of any conductor is zero. All charges reside only on the outer surface of a conductor with cavity. (There are no charges placed in the cavity.)

is charged or charges are induced on a neutral conductor by an external field, all charges reside only on the outer surface of a conductor with cavity.

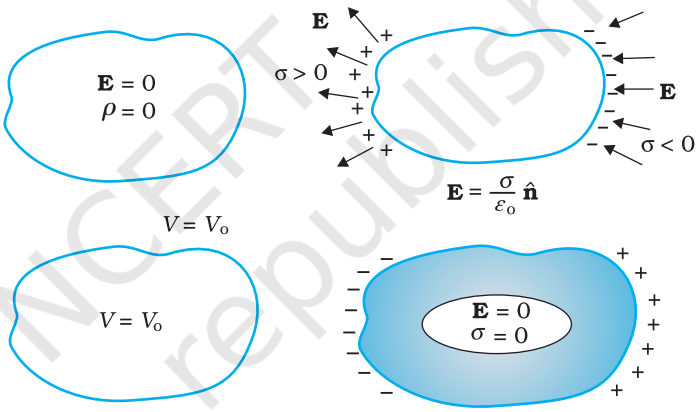

FIGURE 2.19 Some important electrostatic properties of a conductor.

The proofs of the results noted in Fig. 2.18 are omitted here, but we note their important implication. Whatever be the charge and field configuration outside, any cavity in a conductor remains shielded from outside electric influence: *the field inside the cavity is always zero*. This is known as *electrostatic shielding*. The effect can be made use of in protecting sensitive instruments from outside electrical influence. Figure 2.19 gives a summary of the important electrostatic properties of a conductor.

EXAMPLE 2.7

Example 2.7

(a) A comb run through one's dry hair attracts small bits of paper. Why?
What happens if the hair is wet or if it is a rainy day? (Remember, a paper does not conduct electricity.)

(b) Ordinary rubber is an insulator. But special rubber tyres of aircraft are made slightly conducting. Why is this necessary?

(c) Vehicles carrying inflammable materials usually have metallic ropes touching the ground during motion. Why?

(d) A bird perches on a bare high power line, and nothing happens to the bird. A man standing on the ground touches the same line and gets a fatal shock. Why?

Solution

(a) This is because the comb gets charged by friction. The molecules in the paper gets polarised by the charged comb, resulting in a net force of attraction. If the hair is wet, or if it is rainy day, friction between hair and the comb reduces. The comb does not get charged and thus it will not attract small bits of paper.

© NCERT not to be republished

EXAMPLE 2.7

(b) To enable them to conduct charge (produced by friction) to the ground; as too much of static electricity accumulated may result in spark and result in fire.

(c) Reason similar to (b).

(d) Current passes only when there is difference in potential.

2.10 DIELECTRICS AND POLARISATION

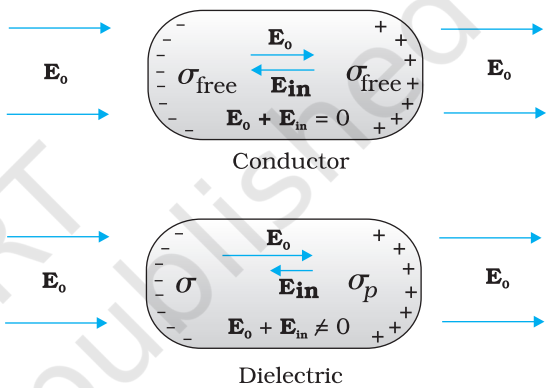

FIGURE 2.20 Difference in behaviour of a conductor and a dielectric in an external electric field.

Dielectrics are non-conducting substances. In contrast to conductors, they have no (or negligible number of) charge carriers. Recall from Section 2.9 what happens when a conductor is placed in an external electric field. The free charge carriers move and charge distribution in the conductor adjusts itself in such a way that the electric field due to induced charges opposes the external field within the conductor. This happens until, in the static situation, the two fields cancel each other and the net electrostatic field in the conductor is zero. In a dielectric, this free movement of charges is not possible. It turns out that the external field induces dipole moment by stretching or re-orienting molecules of the dielectric. The collective effect of all the molecular dipole moments is net charges on the surface of the dielectric which produce a field that opposes the external field. Unlike in a conductor, however, the opposing field so induced does not exactly cancel the external field. It only reduces it. The extent of the effect depends on the nature of the dielectric. To understand the effect, we need to look at the charge distribution of a dielectric at the molecular level.

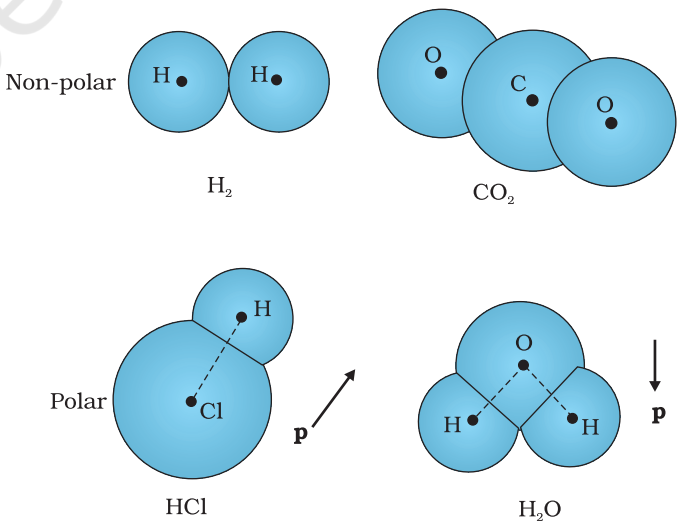

FIGURE 2.21 Some examples of polar and non-polar molecules.

The molecules of a substance may be polar or non-polar. In a non-polar molecule, the centres of positive and negative charges coincide. The molecule then has no permanent (or intrinsic) dipole moment. Examples of non-polar molecules are oxygen (O_2) and hydrogen (H_2) molecules which, because of their symmetry, have no dipole moment. On the other hand, a polar molecule is one in which the centres of positive and negative charges are separated (even when there is no external field). Such molecules have a permanent dipole moment. An ionic molecule such as HCl or a molecule of water (H_2O) are examples of polar molecules.

© NCERT not to be republished

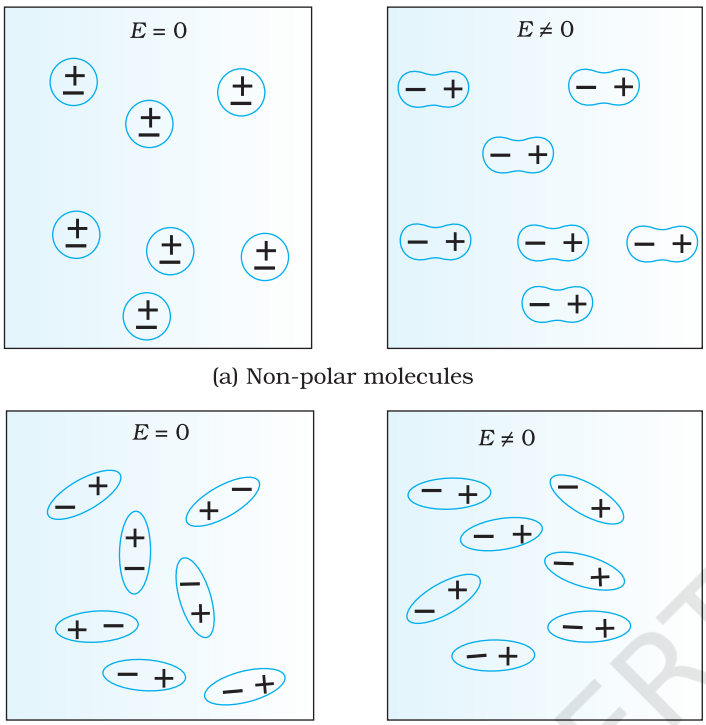

FIGURE 2.22 A dielectric develops a net dipole moment in an external electric field. (a) Non-polar molecules, (b) Polar molecules.

In an external electric field, the positive and negative charges of a non-polar molecule are displaced in opposite directions. The displacement stops when the external force on the constituent charges of the molecule is balanced by the restoring force (due to internal fields in the molecule). The non-polar molecule thus develops an induced dipole moment. The dielectric is said to be polarised by the external field. We consider only the simple situation when the induced dipole moment is in the direction of the field and is proportional to the field strength. (Substances for which this assumption is true are called *linear isotropic dielectrics*.) The induced dipole moments of different molecules add up giving a net dipole moment of the dielectric in the presence of the external field.

A dielectric with polar molecules also develops a net dipole moment in an external field, but for a different reason. In the absence of any external field, the different permanent dipoles are oriented randomly due to thermal agitation; so the total dipole moment is zero. When an external field is applied, the individual dipole moments tend to align with the field. When summed over all the molecules, there is then a net dipole moment in the direction of the external field, i.e., the dielectric is polarised. The extent of polarisation depends on the relative strength of two mutually opposite factors: the dipole potential energy in the external field tending to align the dipoles with the field and thermal energy tending to disrupt the alignment. There may be, in addition, the 'induced dipole moment' effect as for non-polar molecules, but generally the alignment effect is more important for polar molecules.

Thus in either case, whether polar or non-polar, a dielectric develops a net dipole moment in the presence of an external field. The dipole moment per unit volume is called *polarisation* and is denoted by **P**. For linear isotropic dielectrics,

$$\mathbf{P} = \chi_e \mathbf{E} \tag{2.37}$$

where χ_e is a constant characteristic of the dielectric and is known as the *electric susceptibility* of the dielectric medium.

It is possible to relate χ_e to the molecular properties of the substance, but we shall not pursue that here.

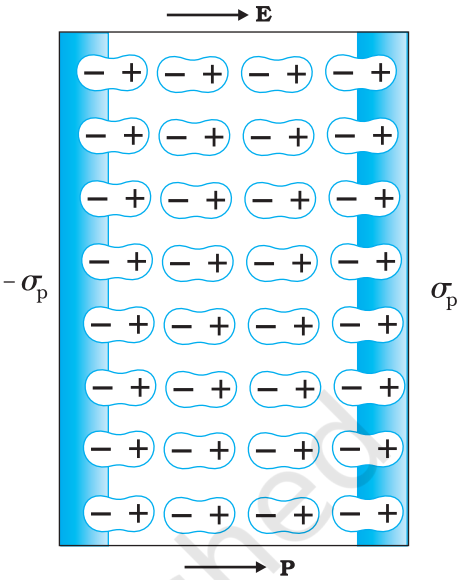

FIGURE 2.23 A uniformly polarised dielectric amounts to induced surface charge density, but no volume charge density.

The question is: how does the polarised dielectric modify the original external field inside it? Let us consider, for simplicity, a rectangular dielectric slab placed in a uniform external field $\mathbf{E}_0$ parallel to two of its faces. The field causes a uniform polarisation **P** of the dielectric. Thus

© NCERT not to be republished

every volume element Δv of the slab has a dipole moment $\mathbf{P}\Delta v$ in the direction of the field. The volume element Δv is macroscopically small but contains a very large number of molecular dipoles. Anywhere inside the dielectric, the volume element Δv has no net charge (though it has net dipole moment). This is, because, the positive charge of one dipole sits close to the negative charge of the adjacent dipole. However, at the surfaces of the dielectric normal to the electric field, there is evidently a net charge density. As seen in Fig 2.23, the positive ends of the dipoles remain unneutralised at the right surface and the negative ends at the left surface. The unbalanced charges are the induced charges due to the external field.

Thus the polarised dielectric is equivalent to two charged surfaces with induced surface charge densities, say σ_p and $-\sigma_p$. Clearly, the field produced by these surface charges opposes the external field. The total field in the dielectric is, thereby, reduced from the case when no dielectric is present. We should note that the surface charge density $\pm\sigma_p$ arises from bound (not free charges) in the dielectric.

2.11 Capacitors and Capacitance

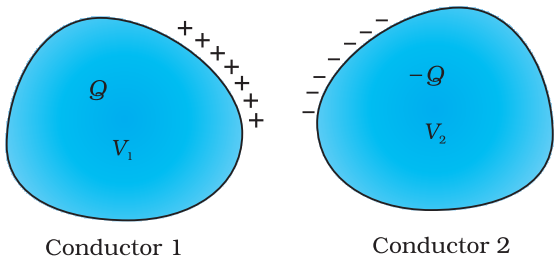

FIGURE 2.24 A system of two conductors separated by an insulator forms a capacitor.

A capacitor is a system of two conductors separated by an insulator (Fig. 2.24). The conductors have charges, say Q_1 and Q_2, and potentials V_1 and V_2. Usually, in practice, the two conductors have charges Q and $-Q$, with potential difference $V = V_1 - V_2$ between them. We shall consider only this kind of charge configuration of the capacitor. (Even a single conductor can be used as a capacitor by assuming the other at infinity.) The conductors may be so charged by connecting them to the two terminals of a battery. Q is called the charge of the capacitor, though this, in fact, is the charge on one of the conductors – the total charge of the capacitor is zero.

The electric field in the region between the conductors is proportional to the charge Q. That is, if the charge on the capacitor is, say doubled, the electric field will also be doubled at every point. (This follows from the direct proportionality between field and charge implied by Coulomb's law and the superposition principle.) Now, potential difference V is the work done per unit positive charge in taking a small test charge from the conductor 2 to 1 against the field. Consequently, V is also proportional to Q, and the ratio Q/V is a constant:

$$C = \frac{Q}{V} \qquad (2.38)$$

The constant C is called the *capacitance* of the capacitor. C is independent of Q or V, as stated above. The capacitance C depends only on the

© NCERT not to be republished

geometrical configuration (shape, size, separation) of the system of two conductors. [As we shall see later, it also depends on the nature of the insulator (dielectric) separating the two conductors.] The SI unit of capacitance is 1 farad (=1 coulomb volt^{-1}) or 1 F = 1 C V^{-1}. A capacitor with fixed capacitance is symbolically shown as –| |–, while the one with variable capacitance is shown as ⫽.

Equation (2.38) shows that for large C, V is small for a given Q. This means a capacitor with large capacitance can hold large amount of charge Q at a relatively small V. This is of practical importance. High potential difference implies strong electric field around the conductors. A strong electric field can ionise the surrounding air and accelerate the charges so produced to the oppositely charged plates, thereby neutralising the charge on the capacitor plates, at least partly. In other words, the charge of the capacitor leaks away due to the reduction in insulating power of the intervening medium.

The maximum electric field that a dielectric medium can withstand without break-down (of its insulating property) is called its *dielectric strength*; for air it is about 3×10^6 Vm^{-1}. For a separation between conductors of the order of 1 cm or so, this field corresponds to a potential difference of 3×10^4 V between the conductors. Thus, for a capacitor to store a large amount of charge without leaking, its capacitance should be high enough so that the potential difference and hence the electric field do not exceed the break-down limits. Put differently, there is a limit to the amount of charge that can be stored on a given capacitor without significant leaking. In practice, a farad is a very big unit; the most common units are its sub-multiples 1 μF = 10^{-6} F, 1 nF = 10^{-9} F, 1 pF = 10^{-12} F, etc. Besides its use in storing charge, a capacitor is a key element of most ac circuits with important functions, as described in Chapter 7.

2.12 The Parallel Plate Capacitor

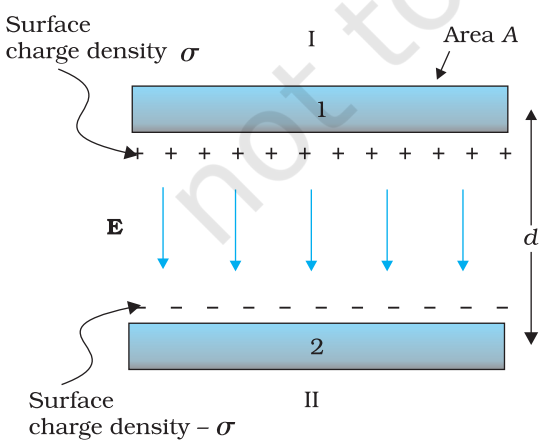

FIGURE 2.25 The parallel plate capacitor.

A parallel plate capacitor consists of two large plane parallel conducting plates separated by a small distance (Fig. 2.25). We first take the intervening medium between the plates to be vacuum. The effect of a dielectric medium between the plates is discussed in the next section. Let A be the area of each plate and d the separation between them. The two plates have charges Q and $-Q$. Since d is much smaller than the linear dimension of the plates ($d^2 << A$), we can use the result on electric field by an infinite plane sheet of uniform surface charge density (Section 1.15). Plate 1 has surface charge density $\sigma = Q/A$ and plate 2 has a surface charge density $-\sigma$. Using Eq. (1.33), the electric field in different regions is:

Outer region I (region above the plate 1),

$$E = \frac{\sigma}{2\varepsilon_0} - \frac{\sigma}{2\varepsilon_0} = 0 \qquad (2.39)$$

© NCERT not to be republished

Outer region II (region below the plate 2),

$$E = \frac{\sigma}{2\varepsilon_0} - \frac{\sigma}{2\varepsilon_0} = 0 \tag{2.40}$$

In the inner region between the plates 1 and 2, the electric fields due to the two charged plates add up, giving

$$E = \frac{\sigma}{2\varepsilon_0} + \frac{\sigma}{2\varepsilon_0} = \frac{\sigma}{\varepsilon_0} = \frac{Q}{\varepsilon_0 A} \tag{2.41}$$

The direction of electric field is from the positive to the negative plate.

Thus, the electric field is localised between the two plates and is uniform throughout. For plates with finite area, this will not be true near the outer boundaries of the plates. The field lines bend outward at the edges – an effect called 'fringing of the field'. By the same token, σ will not be strictly uniform on the entire plate. [E and σ are related by Eq. (2.35).] However, for $d^2 << A$, these effects can be ignored in the regions sufficiently far from the edges, and the field there is given by Eq. (2.41). Now for uniform electric field, potential difference is simply the electric field times the distance between the plates, that is,

$$V = Ed = \frac{1}{\varepsilon_0}\frac{Qd}{A} \tag{2.42}$$

The capacitance C of the parallel plate capacitor is then

$$C = \frac{Q}{V} = = \frac{\varepsilon_0 A}{d} \tag{2.43}$$

which, as expected, depends only on the geometry of the system. For typical values like $A = 1\ \text{m}^2$, $d = 1$ mm, we get

$$C = \frac{8.85 \times 10^{-12}\,\text{C}^2\text{N}^{-1}\text{m}^{-2} \times 1\,\text{m}^2}{10^{-3}\,\text{m}} = 8.85 \times 10^{-9}\,\text{F} \tag{2.44}$$

(You can check that if 1F= 1C V^{-1} = 1C $(\text{NC}^{-1}\text{m})^{-1}$ = 1 $\text{C}^2\,\text{N}^{-1}\text{m}^{-1}$.) This shows that 1F is too big a unit in practice, as remarked earlier. Another way of seeing the 'bigness' of 1F is to calculate the area of the plates needed to have C = 1F for a separation of, say 1 cm:

$$A = \frac{Cd}{\varepsilon_0} = \frac{1\text{F} \times 10^{-2}\text{m}}{8.85 \times 10^{-12}\,\text{C}^2\text{N}^{-1}\text{m}^{-2}} = 10^9\,\text{m}^2 \tag{2.45}$$

which is a plate about 30 km in length and breadth!

2.13 Effect of Dielectric on Capacitance

With the understanding of the behavior of dielectrics in an external field developed in Section 2.10, let us see how the capacitance of a parallel plate capacitor is modified when a dielectric is present. As before, we have two large plates, each of area A, separated by a distance d. The charge on the plates is $\pm Q$, corresponding to the charge density $\pm\sigma$ (with $\sigma = Q/A$). When there is vacuum between the plates,

$$E_0 = \frac{\sigma}{\varepsilon_0}$$

PHYSICS

Factors affecting capacitance, capacitors in action
Interactive Java tutorial
http://micro.magnet.fsu.edu/electromag/java/capacitance/

© NCERT not to be republished

and the potential difference V_0 is

$$V_0 = E_0 d$$

The capacitance C_0 in this case is

$$C_0 = \frac{Q}{V_0} = \varepsilon_0 \frac{A}{d} \tag{2.46}$$

Consider next a dielectric inserted between the plates fully occupying the intervening region. The dielectric is polarised by the field and, as explained in Section 2.10, the effect is equivalent to two charged sheets (at the surfaces of the dielectric normal to the field) with surface charge densities σ_p and $-\sigma_p$. The electric field in the dielectric then corresponds to the case when the net surface charge density on the plates is $\pm(\sigma - \sigma_p)$. That is,

$$E = \frac{\sigma - \sigma_P}{\varepsilon_0} \tag{2.47}$$

so that the potential difference across the plates is

$$V = E d = \frac{\sigma - \sigma_P}{\varepsilon_0} d \tag{2.48}$$

For linear dielectrics, we expect σ_p to be proportional to E_0, i.e., to σ. Thus, $(\sigma - \sigma_p)$ is proportional to σ and we can write

$$\sigma - \sigma_P = \frac{\sigma}{K} \tag{2.49}$$

where K is a constant characteristic of the dielectric. Clearly, $K > 1$. We then have

$$V = \frac{\sigma d}{\varepsilon_0 K} = \frac{Q d}{A \varepsilon_0 K} \tag{2.50}$$

The capacitance C, with dielectric between the plates, is then

$$C = \frac{Q}{V} = \frac{\varepsilon_0 K A}{d} \tag{2.51}$$

The product $\varepsilon_0 K$ is called the *permittivity* of the medium and is denoted by ε

$$\varepsilon = \varepsilon_0 K \tag{2.52}$$

For vacuum $K = 1$ and $\varepsilon = \varepsilon_0$; ε_0 is called the *permittivity of the vacuum*. The dimensionless ratio

$$K = \frac{\varepsilon}{\varepsilon_0} \tag{2.53}$$

is called the *dielectric constant* of the substance. As remarked before, from Eq. (2.49), it is clear that K is greater than 1. From Eqs. (2.46) and (2. 51)

$$K = \frac{C}{C_0} \tag{2.54}$$

Thus, the dielectric constant of a substance is the factor (>1) by which the capacitance increases from its vacuum value, when the dielectric is inserted fully between the plates of a capacitor. Though we arrived at

© NCERT not to be republished

Eq. (2.54) for the case of a parallel plate capacitor, it holds good for any type of capacitor and can, in fact, be viewed in general as a definition of the dielectric constant of a substance.

ELECTRIC DISPLACEMENT

We have introduced the notion of dielectric constant and arrived at Eq. (2.54), without giving the explicit relation between the induced charge density σ_p and the polarisation **P**.

We take without proof the result that

$$\sigma_P = \mathbf{P}\cdot\hat{\mathbf{n}}$$

where $\hat{\mathbf{n}}$ is a unit vector along the outward normal to the surface. Above equation is general, true for any shape of the dielectric. For the slab in Fig. 2.23, **P** is along $\hat{\mathbf{n}}$ at the right surface and opposite to $\hat{\mathbf{n}}$ at the left surface. Thus at the right surface, induced charge density is positive and at the left surface, it is negative, as guessed already in our qualitative discussion before. Putting the equation for electric field in vector form

$$\mathbf{E}\cdot\hat{\mathbf{n}} = \frac{\sigma - \mathbf{P}\cdot\hat{\mathbf{n}}}{\varepsilon_0}$$

or $(\varepsilon_0 \mathbf{E} + \mathbf{P})\cdot\hat{\mathbf{n}} = \sigma$

The quantity $\varepsilon_0 \mathbf{E} + \mathbf{P}$ is called the *electric displacement* and is denoted by **D**. It is a vector quantity. Thus,

$$\mathbf{D} = \varepsilon_0 \mathbf{E} + \mathbf{P},\ \mathbf{D}\cdot\hat{\mathbf{n}} = \sigma,$$

The significance of **D** is this : in vacuum, **E** is related to the free charge density σ. When a dielectric medium is present, the corresponding role is taken up by **D**. For a dielectric medium, it is **D** not **E** that is directly related to free charge density σ, as seen in above equation. Since **P** is in the same direction as **E**, all the three vectors **P**, **E** and **D** are parallel.

The ratio of the magnitudes of **D** and **E** is

$$\frac{D}{E} = \frac{\sigma\varepsilon_0}{\sigma - \sigma_P} = \varepsilon_0 K$$

Thus,

$$\mathbf{D} = \varepsilon_0 K \mathbf{E}$$

and $\mathbf{P} = \mathbf{D} - \varepsilon_0\mathbf{E} = \varepsilon_0 (K-1)\mathbf{E}$

This gives for the electric susceptibility χ_e defined in Eq. (2.37)

$$\chi_e = \varepsilon_0 (K-1)$$

Example 2.8 A slab of material of dielectric constant K has the same area as the plates of a parallel-plate capacitor but has a thickness $(3/4)d$, where d is the separation of the plates. How is the capacitance changed when the slab is inserted between the plates?

Solution Let $E_0 = V_0/d$ be the electric field between the plates when there is no dielectric and the potential difference is V_0. If the dielectric is now inserted, the electric field in the dielectric will be $E = E_0/K$. The potential difference will then be

EXAMPLE 2.8

© NCERT not to be republished

EXAMPLE 2.8

$$V = E_0\left(\frac{1}{4}d\right) + \frac{E_0}{K}\left(\frac{3}{4}d\right)$$

$$= E_0 d\left(\frac{1}{4} + \frac{3}{4K}\right) = V_0\frac{K+3}{4K}$$

The potential difference decreases by the factor $(K + 3)/K$ while the free charge Q_0 on the plates remains unchanged. The capacitance thus increases

$$C = \frac{Q_0}{V} = \frac{4K}{K+3}\frac{Q_0}{V_0} = \frac{4K}{K+3}C_0$$

2.14 Combination of Capacitors

We can combine several capacitors of capacitance $C_1, C_2, \ldots, C_n$ to obtain a system with some effective capacitance C. The effective capacitance depends on the way the individual capacitors are combined. Two simple possibilities are discussed below.

2.14.1 Capacitors in series

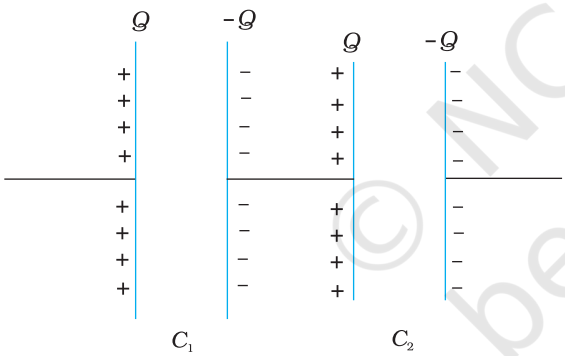

FIGURE 2.26 Combination of two capacitors in series.

Figure 2.26 shows capacitors C_1 and C_2 combined in series.

The left plate of C_1 and the right plate of C_2 are connected to two terminals of a battery and have charges Q and $-Q$, respectively. It then follows that the right plate of C_1 has charge $-Q$ and the left plate of C_2 has charge Q. If this was not so, the net charge on each capacitor would not be zero. This would result in an electric field in the conductor connecting C_1 and C_2. Charge would flow until the net charge on both C_1 and C_2 is zero and there is no electric field in the conductor connecting C_1 and C_2. Thus, in the series combination, charges on the two plates ($\pm Q$) are the same on each capacitor. The total potential drop V across the combination is the sum of the potential drops V_1 and V_2 across C_1 and C_2, respectively.

$$V = V_1 + V_2 = \frac{Q}{C_1} + \frac{Q}{C_2} \tag{2.55}$$

$$\text{i.e., } \frac{V}{Q} = \frac{1}{C_1} + \frac{1}{C_2}, \tag{2.56}$$

Now we can regard the combination as an effective capacitor with charge Q and potential difference V. The *effective capacitance* of the combination is

$$C = \frac{Q}{V} \tag{2.57}$$

We compare Eq. (2.57) with Eq. (2.56), and obtain

$$\frac{1}{C} = \frac{1}{C_1} + \frac{1}{C_2} \tag{2.58}$$

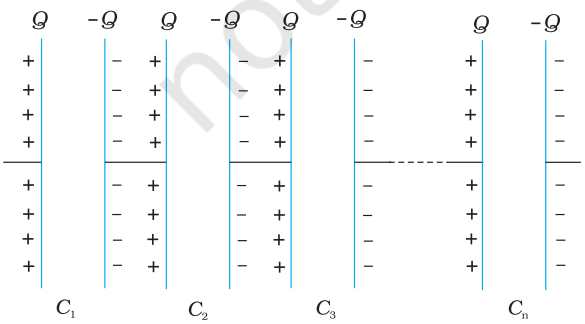

FIGURE 2.27 Combination of n capacitors in series.

© NCERT not to be republished

The proof clearly goes through for any number of capacitors arranged in a similar way. Equation (2.55), for n capacitors arranged in series, generalises to

$$V = V_1 + V_2 + \ldots + V_n = \frac{Q}{C_1} + \frac{Q}{C_2} + \ldots + \frac{Q}{C_n} \qquad (2.59)$$

Following the same steps as for the case of two capacitors, we get the general formula for effective capacitance of a series combination of n capacitors:

$$\frac{1}{C} = \frac{1}{C_1} + \frac{1}{C_2} + \frac{1}{C_3} + \ldots + \frac{1}{C_n} \qquad (2.60)$$

2.14.2 Capacitors in parallel

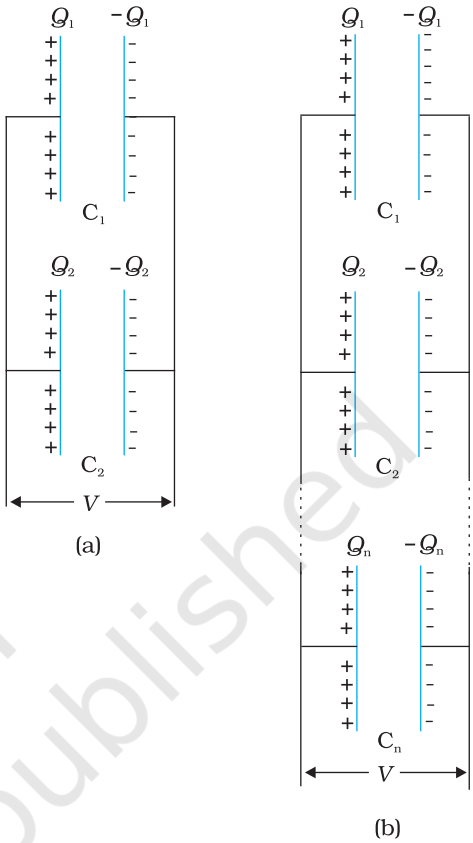

FIGURE 2.28 Parallel combination of (a) two capacitors, (b) n capacitors.

Figure 2.28 (a) shows two capacitors arranged in parallel. In this case, the same potential difference is applied across both the capacitors. But the plate charges ($\pm Q_1$) on capacitor 1 and the plate charges ($\pm Q_2$) on the capacitor 2 are not necessarily the same:

$$Q_1 = C_1 V,\ Q_2 = C_2 V \qquad (2.61)$$

The equivalent capacitor is one with charge

$$Q = Q_1 + Q_2 \qquad (2.62)$$

and potential difference V.

$$Q = CV = C_1 V + C_2 V \qquad (2.63)$$

The effective capacitance C is, from Eq. (2.63),

$$C = C_1 + C_2 \qquad (2.64)$$

The general formula for effective capacitance C for parallel combination of n capacitors [Fig. 2.28 (b)] follows similarly,

$$Q = Q_1 + Q_2 + \ldots + Q_n \qquad (2.65)$$

$$\text{i.e., } CV = C_1 V + C_2 V + \ldots C_n V \qquad (2.66)$$

which gives

$$C = C_1 + C_2 + \ldots C_n \qquad (2.67)$$

Example 2.9

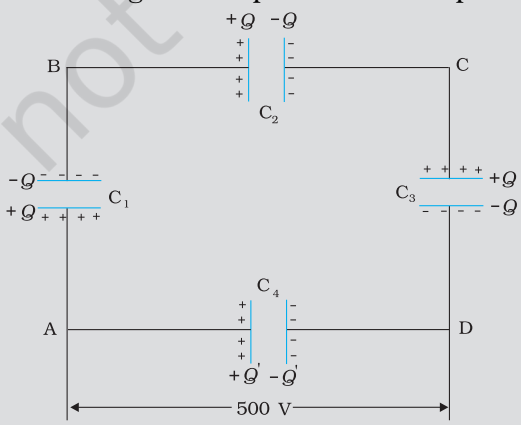

FIGURE 2.29

A network of four 10 μF capacitors is connected to a 500 V supply, as shown in Fig. 2.29. Determine (a) the equivalent capacitance of the network and (b) the charge on each capacitor. (Note, the *charge on a capacitor* is the charge on the plate with higher potential, equal and opposite to the charge on the plate with lower potential.)

EXAMPLE 2.9

© NCERT not to be republished

EXAMPLE 2.9

Solution

(a) In the given network, C_1, C_2 and C_3 are connected in series. The effective capacitance C′ of these three capacitors is given by

$$\frac{1}{C'} = \frac{1}{C_1} + \frac{1}{C_2} + \frac{1}{C_3}$$

For $C_1 = C_2 = C_3 = 10\ \mu F$, $C' = (10/3)\ \mu F$. The network has C' and C_4 connected in parallel. Thus, the equivalent capacitance C of the network is

$$C = C' + C_4 = \left(\frac{10}{3} + 10\right)\ \mu F = 13.3 \mu F$$

(b) Clearly, from the figure, the charge on each of the capacitors, C_1, C_2 and C_3 is the same, say Q. Let the charge on C_4 be Q'. Now, since the potential difference across AB is Q/C_1, across BC is Q/C_2, across CD is Q/C_3, we have

$$\frac{Q}{C_1} + \frac{Q}{C_2} + \frac{Q}{C_3} = 500\ V$$

Also, $Q'/C_4 = 500$ V.

This gives for the given value of the capacitances,

$$Q = 500\,V \times \frac{10}{3}\mu F = 1.7 \times 10^{-3}\,C \text{ and}$$

$$Q' = 500\,V \times 10\,\mu F = 5.0 \times 10^{-3}\,C$$

2.15 ENERGY STORED IN A CAPACITOR

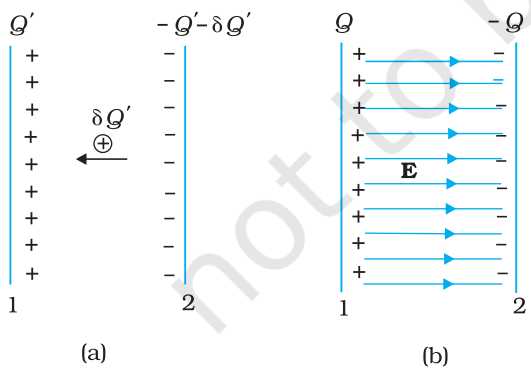

A capacitor, as we have seen above, is a system of two conductors with charge Q and $-Q$. To determine the energy stored in this configuration, consider initially two uncharged conductors 1 and 2. Imagine next a process of transferring charge from conductor 2 to conductor 1 bit by bit, so that at the end, conductor 1 gets charge Q. By charge conservation, conductor 2 has charge $-Q$ at the end (Fig 2.30).

FIGURE 2.30 (a) Work done in a small step of building charge on conductor 1 from Q' to $Q' + \delta Q'$. (b) Total work done in charging the capacitor may be viewed as stored in the energy of electric field between the plates.

In transferring positive charge from conductor 2 to conductor 1, work will be done externally, since at any stage conductor 1 is at a higher potential than conductor 2. To calculate the total work done, we first calculate the work done in a small step involving transfer of an infinitesimal (i.e., vanishingly small) amount of charge. Consider the intermediate situation when the conductors 1 and 2 have charges Q' and $-Q'$ respectively. At this stage, the potential difference V' between conductors 1 to 2 is Q'/C, where C is the capacitance of the system. Next imagine that a small charge $\delta Q'$ is transferred from conductor 2 to 1. Work done in this step ($\delta W'$), resulting in charge Q' on conductor 1 increasing to $Q' + \delta Q'$, is given by

$$\delta W = V' \delta Q' = \frac{Q'}{C} \delta Q' \qquad (2.68)$$

© NCERT not to be republished

Since $\delta Q'$ can be made as small as we like, Eq. (2.68) can be written as

$$\delta W = \frac{1}{2C}[(Q' + \delta Q')^2 - Q'^2] \tag{2.69}$$

Equations (2.68) and (2.69) are identical because the term of second order in $\delta Q'$, i.e., $\delta Q'^2/2C$, is negligible, since $\delta Q'$ is arbitrarily small. The total work done (W) is the sum of the small work (δW) over the very large number of steps involved in building the charge Q' from zero to Q.

$$W = \sum_{\text{sum over all steps}} \delta W$$

$$= \sum_{\text{sum over all steps}} \frac{1}{2C}[(Q' + \delta Q')^2 - Q'^2] \tag{2.70}$$

$$= \frac{1}{2C}[\{\delta Q'^2 - 0\} + \{(2\delta Q')^2 - \delta Q'^2\} + \{(3\delta Q')^2 - (2\delta Q')^2\} + \ldots$$

$$+ \{Q^2 - (Q - \delta Q)^2\}] \tag{2.71}$$

$$= \frac{1}{2C}[Q^2 - 0] = \frac{Q^2}{2C} \tag{2.72}$$

The same result can be obtained directly from Eq. (2.68) by integration

$$W = \int_0^Q \frac{Q'}{C}\delta Q' = \frac{1}{C}\frac{Q'^2}{2}\Big|_0^Q = \frac{Q^2}{2C}$$

This is not surprising since integration is nothing but summation of a large number of small terms.

We can write the final result, Eq. (2.72) in different ways

$$W = \frac{Q^2}{2C} = \frac{1}{2}CV^2 = \frac{1}{2}QV \tag{2.73}$$

Since electrostatic force is conservative, this work is stored in the form of potential energy of the system. For the same reason, the final result for potential energy [Eq. (2.73)] is independent of the manner in which the charge configuration of the capacitor is built up. When the capacitor discharges, this stored-up energy is released. It is possible to view the potential energy of the capacitor as 'stored' in the electric field between the plates. To see this, consider for simplicity, a parallel plate capacitor [of area A(of each plate) and separation d between the plates].

Energy stored in the capacitor

$$= \frac{1}{2}\frac{Q^2}{C} = \frac{(A\sigma)^2}{2} \times \frac{d}{\varepsilon_0 A} \tag{2.74}$$

The surface charge density σ is related to the electric field E between the plates,

$$E = \frac{\sigma}{\varepsilon_0} \tag{2.75}$$

From Eqs. (2.74) and (2.75) , we get

Energy stored in the capacitor

$$U = (1/2)\varepsilon_0 E^2 \times Ad \tag{2.76}$$

© NCERT not to be republished

Note that *Ad* is the volume of the region between the plates (where electric field alone exists). If we define *energy density as energy stored per unit volume of space*, Eq (2.76) shows that

Energy density of electric field,

$$u = (1/2)\varepsilon_0 E^2 \qquad (2.77)$$

Though we derived Eq. (2.77) for the case of a parallel plate capacitor, the result on energy density of an electric field is, in fact, very general and holds true for electric field due to any configuration of charges.

Example 2.10

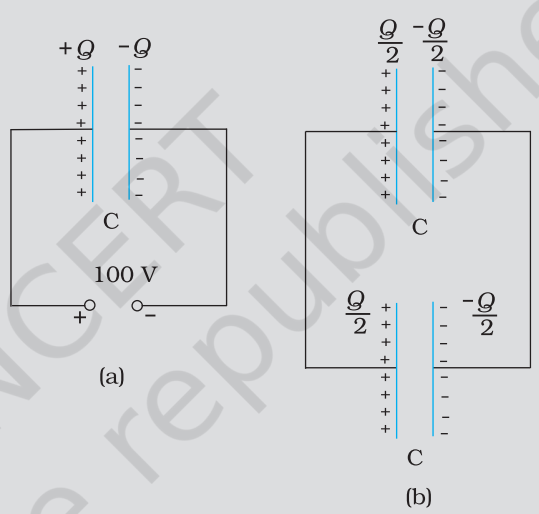

FIGURE 2.31

Solution

(a) A 900 pF capacitor is charged by 100 V battery [Fig. 2.31(a)]. How much electrostatic energy is stored by the capacitor? (b) The capacitor is disconnected from the battery and connected to another 900 pF capacitor [Fig. 2.31(b)]. What is the electrostatic energy stored by the system?

(a) The charge on the capacitor is

$Q = CV = 900 \times 10^{-12}\ \text{F} \times 100\ \text{V} = 9 \times 10^{-8}\ \text{C}$

The energy stored by the capacitor is

$= (1/2)\ CV^2 = (1/2)\ QV$

$= (1/2) \times 9 \times 10^{-8}\text{C} \times 100\ \text{V} = 4.5 \times 10^{-6}\ \text{J}$

(b) In the steady situation, the two capacitors have their positive plates at the same potential, and their negative plates at the same potential. Let the common potential difference be V′. The charge on each capacitor is then $Q' = CV'$. By charge conservation, $Q' = Q/2$. This implies $V' = V/2$. The total energy of the system is

$$= 2 \times \frac{1}{2} Q' V' = \frac{1}{4} QV = 2.25 \times 10^{-6}\text{J}$$

Thus in going from (a) to (b), though no charge is lost; the final energy is only half the initial energy. *Where has the remaining energy gone?*

There is a transient period before the system settles to the situation (b). During this period, a transient current flows from the first capacitor to the second. Energy is lost during this time in the form of heat and electromagnetic radiation.

EXAMPLE 2.10

© NCERT not to be republished

2.16 Van De Graaff Generator

This is a machine that can build up high voltages of the order of a few million volts. The resulting large electric fields are used to accelerate charged particles (electrons, protons, ions) to high energies needed for experiments to probe the small scale structure of matter. The principle underlying the machine is as follows.

PHYSICS

Van de Graaff generator, principle and demonstration:
http://www.physics.gla.ac.uk/~kskeldon/PubSci/exhibits/E10/

Suppose we have a large spherical conducting shell of radius R, on which we place a charge Q. This charge spreads itself uniformly all over the sphere. As we have seen in Section 1.14, the field outside the sphere is just that of a point charge Q at the centre; while the field inside the sphere vanishes. So the potential outside is that of a point charge; and inside it is constant, namely the value at the radius R. We thus have:

Potential inside conducting spherical shell of radius R carrying charge Q = constant

$$= \frac{1}{4\pi\varepsilon_0}\frac{Q}{R} \tag{2.78}$$

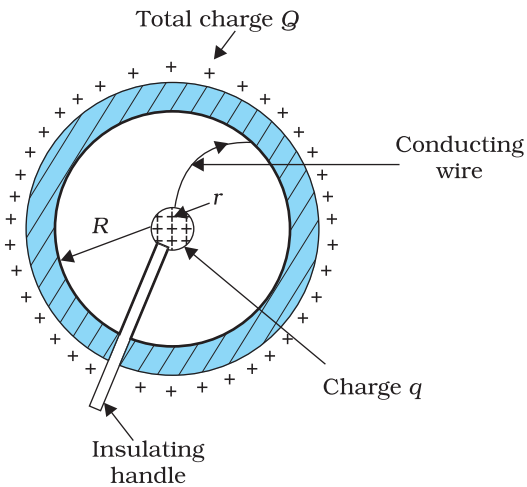

FIGURE 2.32 Illustrating the principle of the electrostatic generator.

Now, as shown in Fig. 2.32, let us suppose that in some way we introduce a small sphere of radius r, carrying some charge q, into the large one, and place it at the centre. The potential due to this new charge clearly has the following values at the radii indicated:

Potential due to small sphere of radius r carrying charge q

$$= \frac{1}{4\pi\varepsilon_0}\frac{q}{r} \text{ at surface of small sphere}$$

$$= \frac{1}{4\pi\varepsilon_0}\frac{q}{R} \text{ at large shell of radius } R. \tag{2.79}$$

Taking both charges q and Q into account we have for the total potential V and the potential difference the values

$$V(R) = \frac{1}{4\pi\varepsilon_0}\left(\frac{Q}{R} + \frac{q}{R}\right)$$

$$V(r) = \frac{1}{4\pi\varepsilon_0}\left(\frac{Q}{R} + \frac{q}{r}\right)$$

$$V(r) - V(R) = \frac{q}{4\pi\varepsilon_0}\left(\frac{1}{r} - \frac{1}{R}\right) \tag{2.80}$$

Assume now that q is positive. We see that, independent of the amount of charge Q that may have accumulated on the larger sphere and even if it is positive, the inner sphere is always at a higher potential: the difference $V(r)$–$V(R)$ is positive. The potential due to Q is constant upto radius R and so cancels out in the difference!

This means that if we now connect the smaller and larger sphere by a wire, the charge q on the former

© NCERT not to be republished

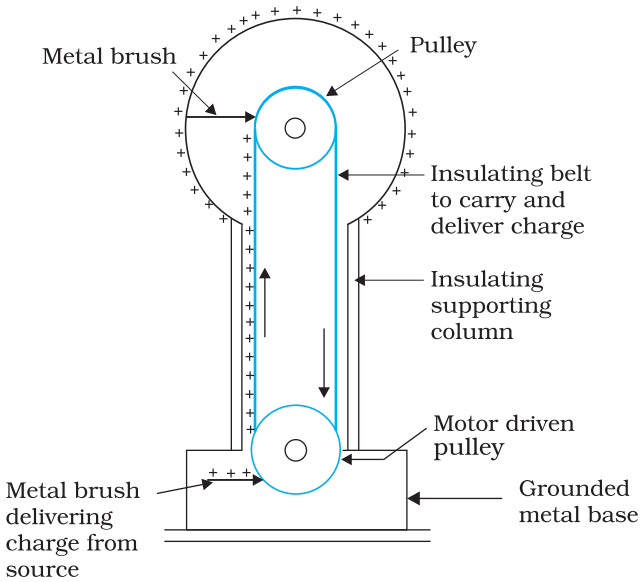

FIGURE 2.33 Principle of construction of Van de Graaff generator.

will immediately flow onto the matter, even though the charge Q may be quite large. The natural tendency is for positive charge to move from higher to lower potential. Thus, provided we are somehow able to introduce the small charged sphere into the larger one, we can in this way keep piling up larger and larger amount of charge on the latter. The potential (Eq. 2.78) at the outer sphere would also keep rising, at least until we reach the breakdown field of air.

This is the principle of the van de Graaff generator. It is a machine capable of building up potential difference of a few million volts, and fields close to the breakdown field of air which is about 3×10^6 V/m. A schematic diagram of the van de Graaff generator is given in Fig. 2.33. A large spherical conducting shell (of few metres radius) is supported at a height several meters above the ground on an insulating column. A long narrow endless belt insulating material, like rubber or silk, is wound around two pulleys – one at ground level, one at the centre of the shell. This belt is kept continuously moving by a motor driving the lower pulley. It continuously carries positive charge, sprayed on to it by a brush at ground level, to the top. There it transfers its positive charge to another conducting brush connected to the large shell. Thus positive charge is transferred to the shell, where it spreads out uniformly on the outer surface. In this way, voltage differences of as much as 6 or 8 million volts (with respect to ground) can be built up.

© NCERT not to be republished

SUMMARY

1. Electrostatic force is a conservative force. Work done by an external force (equal and opposite to the electrostatic force) in bringing a charge q from a point R to a point P is $V_P - V_R$, which is the difference in potential energy of charge q between the final and initial points.
2. Potential at a point is the work done per unit charge (by an external agency) in bringing a charge from infinity to that point. Potential at a point is arbitrary to within an additive constant, since it is the potential difference between two points which is physically significant. If potential at infinity is chosen to be zero; potential at a point with position vector **r** due to a point charge Q placed at the origin is given is given by

$$V(\mathbf{r}) = \frac{1}{4\pi\varepsilon_o}\frac{Q}{r}$$

3. The electrostatic potential at a point with position vector **r** due to a point dipole of dipole moment **p** placed at the origin is

$$V(\mathbf{r}) = \frac{1}{4\pi\varepsilon_o}\frac{\mathbf{p}\cdot\hat{\mathbf{r}}}{r^2}$$

The result is true also for a dipole (with charges $-q$ and q separated by $2a$) for $r >> a$.

4. For a charge configuration q_1, q_2, ..., q_n with position vectors $\mathbf{r}_1$, $\mathbf{r}_2$, ... $\mathbf{r}_n$, the potential at a point P is given by the superposition principle

$$V = \frac{1}{4\pi\varepsilon_0}\left(\frac{q_1}{r_{1P}} + \frac{q_2}{r_{2P}} + \ldots + \frac{q_n}{r_{nP}}\right)$$

where r_{1P} is the distance between q_1 and P, as and so on.

5. An equipotential surface is a surface over which potential has a constant value. For a point charge, concentric spheres centered at a location of the charge are equipotential surfaces. The electric field **E** at a point is perpendicular to the equipotential surface through the point. **E** is in the direction of the steepest decrease of potential.

6. Potential energy stored in a system of charges is the work done (by an external agency) in assembling the charges at their locations. Potential energy of two charges q_1, q_2 at $\mathbf{r}_1$, $\mathbf{r}_2$ is given by

$$U = \frac{1}{4\pi\varepsilon_0}\frac{q_1 q_2}{r_{12}}$$

where r_{12} is distance between q_1 and q_2.

7. The potential energy of a charge q in an external potential $V(\mathbf{r})$ is $qV(\mathbf{r})$. The potential energy of a dipole moment **p** in a uniform electric field **E** is $-\mathbf{p}\cdot\mathbf{E}$.

8. Electrostatics field **E** is zero in the interior of a conductor; just outside the surface of a charged conductor, **E** is normal to the surface given by

$\mathbf{E} = \frac{\sigma}{\varepsilon_0}\hat{\mathbf{n}}$ where $\hat{\mathbf{n}}$ is the unit vector along the outward normal to the surface and σ is the surface charge density. Charges in a conductor can reside only at its surface. Potential is constant within and on the surface of a conductor. In a cavity within a conductor (with no charges), the electric field is zero.

9. A capacitor is a system of two conductors separated by an insulator. Its capacitance is defined by $C = Q/V$, where Q and $-Q$ are the charges on the two conductors and V is the potential difference between them. C is determined purely geometrically, by the shapes, sizes and relative positions of the two conductors. The unit of capacitance is farad:, 1 F = 1 C V^{-1}. For a parallel plate capacitor (with vacuum between the plates),

$$C = \varepsilon_0 \frac{A}{d}$$

where A is the area of each plate and d the separation between them.

10. If the medium between the plates of a capacitor is filled with an insulating substance (dielectric), the electric field due to the charged plates induces a net dipole moment in the dielectric. This effect, called polarisation, gives rise to a field in the opposite direction. The net electric field inside the dielectric and hence the potential difference between the plates is thus reduced. Consequently, the capacitance C increases from its value C_0 when there is no medium (vacuum),

$C = KC_0$

where K is the dielectric constant of the insulating substance.

© NCERT not to be republished

11. For capacitors in the series combination, the total capacitance C is given by

$$\frac{1}{C} = \frac{1}{C_1} + \frac{1}{C_2} + \frac{1}{C_3} + \ldots$$

In the parallel combination, the total capacitance C is:

$C = C_1 + C_2 + C_3 + \ldots$

where C_1, C_2, C_3... are individual capacitances.

12. The energy U stored in a capacitor of capacitance C, with charge Q and voltage V is

$$U = \frac{1}{2}QV = \frac{1}{2}CV^2 = \frac{1}{2}\frac{Q^2}{C}$$

The electric energy density (energy per unit volume) in a region with electric field is $(1/2)\varepsilon_0 E^2$.

13. A Van de Graaff generator consists of a large spherical conducting shell (a few metre in diameter). By means of a moving belt and suitable brushes, charge is continuously transferred to the shell and potential difference of the order of several million volts is built up, which can be used for accelerating charged particles.

Physical quantity	Symbol	Dimensions	Unit	Remark
Potential	ϕ or V	$[M^1 L^2 T^{-3} A^{-1}]$	V	Potential difference is physically significant
Capacitance	C	$[M^{-1} L^{-2} T^{-4} A^2]$	F	
Polarisation	**P**	$[L^{-2} AT]$	$C\ m^{-2}$	Dipole moment per unit volume
Dielectric constant	K	[Dimensionless]		

POINTS TO PONDER

1. Electrostatics deals with forces between charges at rest. But if there is a force on a charge, how can it be at rest? Thus, when we are talking of electrostatic force between charges, it should be understood that each charge is being kept at rest by some unspecified force that opposes the net Coulomb force on the charge.
2. A capacitor is so configured that it confines the electric field lines within a small region of space. Thus, even though field may have considerable strength, the potential difference between the two conductors of a capacitor is small.
3. Electric field is discontinuous across the surface of a spherical charged shell. It is zero inside and $\frac{\sigma}{\varepsilon_0}\hat{\mathbf{n}}$ outside. Electric potential is, however continuous across the surface, equal to $q/4\pi\varepsilon_0 R$ at the surface.
4. The torque $\mathbf{p} \times \mathbf{E}$ on a dipole causes it to oscillate about $\mathbf{E}$. Only if there is a dissipative mechanism, the oscillations are damped and the dipole eventually aligns with $\mathbf{E}$.

© NCERT not to be republished

5. Potential due to a charge q at its own location is not defined – it is infinite.
6. In the expression $qV(\mathbf{r})$ for potential energy of a charge q, $V(\mathbf{r})$ is the potential due to external charges and not the potential due to q. As seen in point 5, this expression will be ill-defined if $V(\mathbf{r})$ includes potential due to a charge q itself.
7. A cavity inside a conductor is shielded from outside electrical influences. It is worth noting that electrostatic shielding does not work the other way round; that is, if you put charges inside the cavity, the exterior of the conductor is not shielded from the fields by the inside charges.

EXERCISES

2.1 Two charges 5×10^{-8} C and -3×10^{-8} C are located 16 cm apart. At what point(s) on the line joining the two charges is the electric potential zero? Take the potential at infinity to be zero.

2.2 A regular hexagon of side 10 cm has a charge 5 μC at each of its vertices. Calculate the potential at the centre of the hexagon.

2.3 Two charges 2 μC and –2 μC are placed at points A and B 6 cm apart.

(a) Identify an equipotential surface of the system.

(b) What is the direction of the electric field at every point on this surface?

2.4 A spherical conductor of radius 12 cm has a charge of 1.6×10^{-7}C distributed uniformly on its surface. What is the electric field

(a) inside the sphere

(b) just outside the sphere

(c) at a point 18 cm from the centre of the sphere?

2.5 A parallel plate capacitor with air between the plates has a capacitance of 8 pF (1pF = 10^{-12} F). What will be the capacitance if the distance between the plates is reduced by half, and the space between them is filled with a substance of dielectric constant 6?

2.6 Three capacitors each of capacitance 9 pF are connected in series.

(a) What is the total capacitance of the combination?

(b) What is the potential difference across each capacitor if the combination is connected to a 120 V supply?

2.7 Three capacitors of capacitances 2 pF, 3 pF and 4 pF are connected in parallel.

(a) What is the total capacitance of the combination?

(b) Determine the charge on each capacitor if the combination is connected to a 100 V supply.

2.8 In a parallel plate capacitor with air between the plates, each plate has an area of 6×10^{-3} m^2 and the distance between the plates is 3 mm. Calculate the capacitance of the capacitor. If this capacitor is connected to a 100 V supply, what is the charge on each plate of the capacitor?

© NCERT not to be republished

2.9 Explain what would happen if in the capacitor given in Exercise 2.8, a 3 mm thick mica sheet (of dielectric constant = 6) were inserted between the plates,
(a) while the voltage supply remained connected.
(b) after the supply was disconnected.

2.10 A 12pF capacitor is connected to a 50V battery. How much electrostatic energy is stored in the capacitor?

2.11 A 600pF capacitor is charged by a 200V supply. It is then disconnected from the supply and is connected to another uncharged 600 pF capacitor. How much electrostatic energy is lost in the process?

ADDITIONAL EXERCISES

2.12 A charge of 8 mC is located at the origin. Calculate the work done in taking a small charge of -2×10^{-9} C from a point P (0, 0, 3 cm) to a point Q (0, 4 cm, 0), via a point R (0, 6 cm, 9 cm).

2.13 A cube of side *b* has a charge *q* at each of its vertices. Determine the potential and electric field due to this charge array at the centre of the cube.

2.14 Two tiny spheres carrying charges 1.5 μC and 2.5 μC are located 30 cm apart. Find the potential and electric field:
(a) at the mid-point of the line joining the two charges, and
(b) at a point 10 cm from this midpoint in a plane normal to the line and passing through the mid-point.

2.15 A spherical conducting shell of inner radius r_1 and outer radius r_2 has a charge *Q*.
(a) A charge *q* is placed at the centre of the shell. What is the surface charge density on the inner and outer surfaces of the shell?
(b) Is the electric field inside a cavity (with no charge) zero, even if the shell is not spherical, but has any irregular shape? Explain.

2.16 (a) Show that the normal component of electrostatic field has a discontinuity from one side of a charged surface to another given by

$$(\mathbf{E}_2 - \mathbf{E}_1)\cdot\hat{\mathbf{n}} = \frac{\sigma}{\varepsilon_0}$$

where $\hat{\mathbf{n}}$ is a unit vector normal to the surface at a point and σ is the surface charge density at that point. (The direction of $\hat{\mathbf{n}}$ is from side 1 to side 2.) Hence show that just outside a conductor, the electric field is $\sigma\,\hat{\mathbf{n}}/\varepsilon_0$.
(b) Show that the tangential component of electrostatic field is continuous from one side of a charged surface to another. [Hint: For (a), use Gauss's law. For, (b) use the fact that work done by electrostatic field on a closed loop is zero.]

2.17 A long charged cylinder of linear charged density λ is surrounded by a hollow co-axial conducting cylinder. What is the electric field in the space between the two cylinders?

2.18 In a hydrogen atom, the electron and proton are bound at a distance of about 0.53 Å:

© NCERT not to be republished

(a) Estimate the potential energy of the system in eV, taking the zero of the potential energy at infinite separation of the electron from proton.

(b) What is the minimum work required to free the electron, given that its kinetic energy in the orbit is half the magnitude of potential energy obtained in (a)?

(c) What are the answers to (a) and (b) above if the zero of potential energy is taken at 1.06 Å separation?

2.19 If one of the two electrons of a H_2 molecule is removed, we get a hydrogen molecular ion H_2^+. In the ground state of an H_2^+, the two protons are separated by roughly 1.5 Å, and the electron is roughly 1 Å from each proton. Determine the potential energy of the system. Specify your choice of the zero of potential energy.

2.20 Two charged conducting spheres of radii a and b are connected to each other by a wire. What is the ratio of electric fields at the surfaces of the two spheres? Use the result obtained to explain why charge density on the sharp and pointed ends of a conductor is higher than on its flatter portions.

2.21 Two charges $-q$ and $+q$ are located at points (0, 0, $-a$) and (0, 0, a), respectively.

(a) What is the electrostatic potential at the points (0, 0, z) and (x, y, 0) ?

(b) Obtain the dependence of potential on the distance r of a point from the origin when $r/a >> 1$.

(c) How much work is done in moving a small test charge from the point (5,0,0) to (–7,0,0) along the x-axis? Does the answer change if the path of the test charge between the same points is not along the x-axis?

2.22

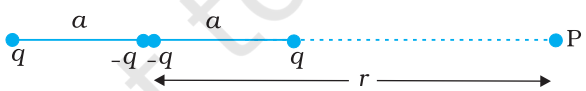

FIGURE 2.34

Figure 2.34 shows a charge array known as an *electric quadrupole*. For a point on the axis of the quadrupole, obtain the dependence of potential on r for $r/a >> 1$, and contrast your results with that due to an electric dipole, and an electric monopole (i.e., a single charge).

2.23 An electrical technician requires a capacitance of 2 μF in a circuit across a potential difference of 1 kV. A large number of 1 μF capacitors are available to him each of which can withstand a potential difference of not more than 400 V. Suggest a possible arrangement that requires the minimum number of capacitors.

2.24 What is the area of the plates of a 2 F parallel plate capacitor, given that the separation between the plates is 0.5 cm? [You will realise from your answer why ordinary capacitors are in the range of μF or less. However, electrolytic capacitors do have a much larger capacitance (0.1 F) because of very minute separation between the conductors.]

© NCERT not to be republished

2.25

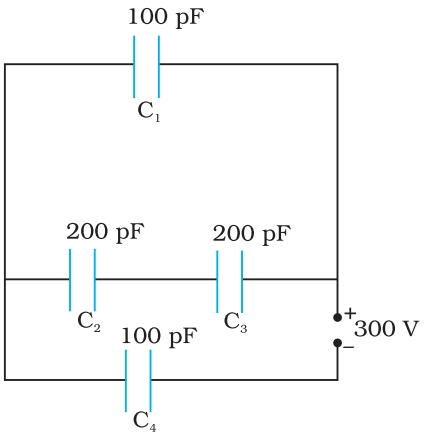

FIGURE 2.35

Obtain the equivalent capacitance of the network in Fig. 2.35. For a 300 V supply, determine the charge and voltage across each capacitor.

2.26 The plates of a parallel plate capacitor have an area of 90 cm^2 each and are separated by 2.5 mm. The capacitor is charged by connecting it to a 400 V supply.

(a) How much electrostatic energy is stored by the capacitor?

(b) View this energy as stored in the electrostatic field between the plates, and obtain the energy per unit volume u. Hence arrive at a relation between u and the magnitude of electric field E between the plates.

2.27 A 4 μF capacitor is charged by a 200 V supply. It is then disconnected from the supply, and is connected to another uncharged 2 μF capacitor. How much electrostatic energy of the first capacitor is lost in the form of heat and electromagnetic radiation?

2.28 Show that the force on each plate of a parallel plate capacitor has a magnitude equal to (½) QE, where Q is the charge on the capacitor, and E is the magnitude of electric field between the plates. Explain the origin of the factor ½.

2.29

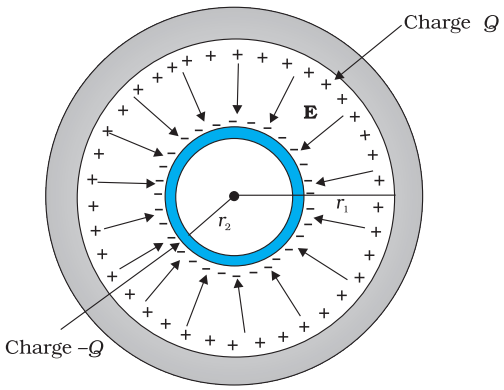

FIGURE 2.36

A spherical capacitor consists of two concentric spherical conductors, held in position by suitable insulating supports (Fig. 2.36). Show

© NCERT not to be republished

that the capacitance of a spherical capacitor is given by

$$C = \frac{4\pi\varepsilon_0 r_1 r_2}{r_1 - r_2}$$

where r_1 and r_2 are the radii of outer and inner spheres, respectively.

2.30 A spherical capacitor has an inner sphere of radius 12 cm and an outer sphere of radius 13 cm. The outer sphere is earthed and the inner sphere is given a charge of 2.5 μC. The space between the concentric spheres is filled with a liquid of dielectric constant 32.

(a) Determine the capacitance of the capacitor.

(b) What is the potential of the inner sphere?

(c) Compare the capacitance of this capacitor with that of an isolated sphere of radius 12 cm. Explain why the latter is much smaller.

2.31 Answer carefully:

(a) Two large conducting spheres carrying charges Q_1 and Q_2 are brought close to each other. Is the magnitude of electrostatic force between them exactly given by $Q_1 Q_2/4\pi\varepsilon_0 r^2$, where r is the distance between their centres?

(b) If Coulomb's law involved $1/r^3$ dependence (instead of $1/r^2$), would Gauss's law be still true ?

(c) A small test charge is released at rest at a point in an electrostatic field configuration. Will it travel along the field line passing through that point?

(d) What is the work done by the field of a nucleus in a complete circular orbit of the electron? What if the orbit is elliptical?

(e) We know that electric field is discontinuous across the surface of a charged conductor. Is electric potential also discontinuous there?

(f) What meaning would you give to the capacitance of a single conductor?

(g) Guess a possible reason why water has a much greater dielectric constant (= 80) than say, mica (= 6).

2.32 A cylindrical capacitor has two co-axial cylinders of length 15 cm and radii 1.5 cm and 1.4 cm. The outer cylinder is earthed and the inner cylinder is given a charge of 3.5 μC. Determine the capacitance of the system and the potential of the inner cylinder. Neglect end effects (i.e., bending of field lines at the ends).

2.33 A parallel plate capacitor is to be designed with a voltage rating 1 kV, using a material of dielectric constant 3 and dielectric strength about 10^7 Vm^{-1}. (Dielectric strength is the maximum electric field a material can tolerate without breakdown, i.e., without starting to conduct electricity through partial ionisation.) For safety, we should like the field never to exceed, say 10% of the dielectric strength. What minimum area of the plates is required to have a capacitance of 50 pF?

2.34 Describe schematically the equipotential surfaces corresponding to

(a) a constant electric field in the z-direction,

(b) a field that uniformly increases in magnitude but remains in a constant (say, z) direction,

© NCERT not to be republished

(c) a single positive charge at the origin, and

(d) a uniform grid consisting of long equally spaced parallel charged wires in a plane.

2.35 In a Van de Graaff type generator a spherical metal shell is to be a 15×10^6 V electrode. The dielectric strength of the gas surrounding the electrode is 5×10^7 Vm^{-1}. What is the minimum radius of the spherical shell required? (You will learn from this exercise why one cannot build an electrostatic generator using a very small shell which requires a small charge to acquire a high potential.)

2.36 A small sphere of radius r_1 and charge q_1 is enclosed by a spherical shell of radius r_2 and charge q_2. Show that if q_1 is positive, charge will necessarily flow from the sphere to the shell (when the two are connected by a wire) no matter what the charge q_2 on the shell is.

2.37 Answer the following:

(a) The top of the atmosphere is at about 400 kV with respect to the surface of the earth, corresponding to an electric field that decreases with altitude. Near the surface of the earth, the field is about 100 Vm^{-1}. Why then do we not get an electric shock as we step out of our house into the open? (Assume the house to be a steel cage so there is no field inside!)

(b) A man fixes outside his house one evening a two metre high insulating slab carrying on its top a large aluminium sheet of area $1 m^2$. Will he get an electric shock if he touches the metal sheet next morning?

(c) The discharging current in the atmosphere due to the small conductivity of air is known to be 1800 A on an average over the globe. Why then does the atmosphere not discharge itself completely in due course and become electrically neutral? In other words, what keeps the atmosphere charged?

(d) What are the forms of energy into which the electrical energy of the atmosphere is dissipated during a lightning?

(Hint: The earth has an electric field of about 100 Vm^{-1} at its surface in the downward direction, corresponding to a surface charge density = -10^{-9} C m^{-2}. Due to the slight conductivity of the atmosphere up to about 50 km (beyond which it is good conductor), about + 1800 C is pumped every second into the earth as a whole. The earth, however, does not get discharged since thunderstorms and lightning occurring continually all over the globe pump an equal amount of negative charge on the earth.)

© NCERT not to be republished